Name: _____

148 + 732 =	564 + 652 =	915 + 414 =	454 + 870 =	195 + 619 =
□06 + 18□ = □88	□0□ + 8□8 = 1127	□57 + 91□ = 1□70	□□1 + 53□ = 953	145 + □□0 = 5□5
844 + 149 =	416 + 596 =	550 + 264 =	272 + 399 =	730 + 609 =
□□□ + 965 = 1167	962 + □81 = 1□□3	374 + □□□ = 861	□5□ + 891 = □□43	5□3 + □42 = 10□5
833 + 809 =	790 + 885 =	427 + 822 =	776 + 889 =	770 + 879 =
□7□ + 721 = □97	60□ + 943 = □□43	3□□ + □25 = 588	7□□ + 816 = □519	3□□ + □2□ = 447

Name: _____

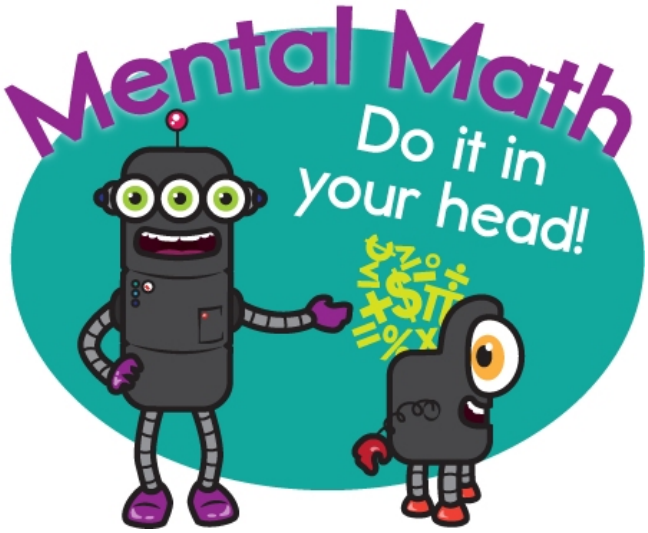

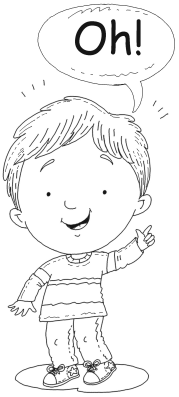

	+1	-1	+10	-10	+5	-5
39						
82						
73						
54						
25						
660						
447						
328						
176						
751						

Name: _____

Ms. Wilson built a low fence around her beehives. She used 39 feet of fencing. How many yards of fencing did she use?

That pizza is yours. It is cut into six pieces. This pizza is mine. It is cut into two pieces. The drink is ours. We will eat four pieces of your pizza. What fraction of your pizza will we eat?

How old is John? All you know is that his age is a two-digit number in which the sum of the tens and ones is 8. Can you list five different possible ages?

Can you name the mystery three-digit number?

One of the digits is 5.

If you multiply the hundreds and the ones digits, the product is 15.

The tens digit is 3 more than the hundreds digit.

If you add the hundreds and the tens digits, the sum is 13.

word root **post** can mean **after** **postscript**

Name: _____

Mental Math — #1 —

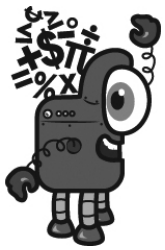

☺ Start with the number of days in May. **31**

☺ Add the digits in your number. The sum of that is your new number. _____

1 2 8 2 4 4 9 5 3 3 (Circle your answer to double check you are correct.)

☺ Add the number of inches in 1 foot. _____

5 1 6 7 1 6 7 9 3 2

☺ Increase that number by 14. _____

4 0 7 3 0 5 2 1 1 8

☺ Add half of 12. _____

9 5 4 0 8 4 3 3 6 2

Mental Math — #2 —

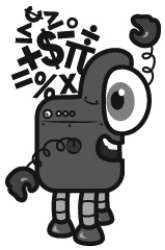

■ Start with the number 173. _____

4 5 6 2 1 7 3 6 2 4 (Circle your answer to double check you are correct.)

■ Add 3 tens. _____

2 7 4 3 9 4 2 0 3 1

■ Add 8 hundreds. _____

7 1 0 0 3 5 5 4 9 4

■ Add the number of cups in 1 quart. _____

9 9 5 2 2 1 0 0 7 1

■ Subtract 1 ten. _____

8 8 4 8 9 9 7 8 7 7

Name: _____

Eric went to the beach. He found 3 quarters, 1 nickel, 5 dimes, and 7 pennies. How much money did he find in all?

Six penguins went fishing. Four penguins caught some fish. What fraction of the penguins did NOT catch any fish?

Sean has 4 dimes, 1 nickel, and 14 pennies. How much money does he have?

Circle the best estimate for the answer to:

148 + 113

210 170 150 260

$$\begin{array}{r} 30 \\ 24 \\ +\ 35 \\ \hline \end{array} \qquad \begin{array}{r} 32 \\ 30 \\ +\ 10 \\ \hline \end{array}$$

9 + ☐ = 14

6 + ☐ = 9

Write a word to describe December.

_____

434 457 443 477

Write the numbers in order from least to greatest.

least _____ _____ _____ greatest

Round to the nearest hundred.

9,856 is rounded to _____

83,994 is rounded to _____

89,234 is rounded to _____

$$\begin{array}{r} 33 \\ +\ 15 \\ \hline \end{array}$$

Can you think of a five-letter word that has the vowel E in it?

_____

Name: _____

Sudoku Sums of 10

Each row, column, and box must have the numbers 1 through 6.
Hint: Look for sudoku sums. The sum of the two boxes inside of the dashed lines is 10.

Here is an example of a sudoku sum of 10: 4 6

4				1	3
1		5			4
		2			
3					
	2	4		3	

$$\begin{array}{r} 22 \\ +\ 56 \\ \hline \end{array}$$

Write the correct symbol.

< = >

432 ◯ 1,432

58 + 7 = _____

$$\begin{array}{r} 96 \\ -\ 34 \\ \hline \end{array} \qquad \begin{array}{r} 96 \\ -\ 27 \\ \hline \end{array}$$

Write + or - in the circles.

6 ◯ 6 = 2 ◯ 2

3 ◯ 2 ◯ 1 = 5 ◯ 4 ◯ 7

$$\begin{array}{r} 71 \\ -\ 67 \\ \hline \end{array} \qquad \begin{array}{r} 44 \\ -\ 30 \\ \hline \end{array}$$

word root **spec** can mean **examine or look** **specification, inspect, retrospect**

Name: _____

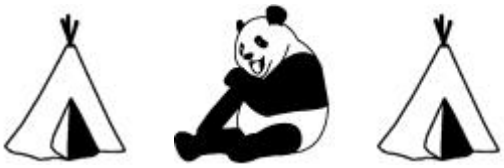

Draw 3 pictures in the correct order. Use each of the clues so you will know what to draw.

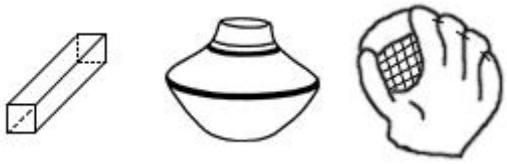

Draw 1 of these 3 pictures.
The picture IS in the correct spot.

Draw 1 of these 3 pictures.
The picture is NOT in the correct spot.

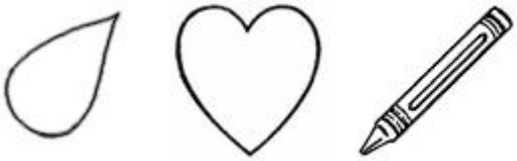

Draw 1 of these 3 pictures.
The picture is NOT in the correct spot.

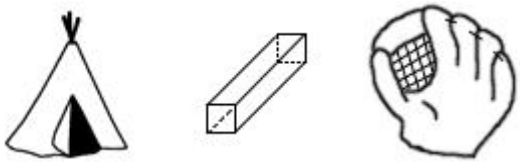

Draw 2 of these 3 pictures.
The pictures to use are in the correct spot.

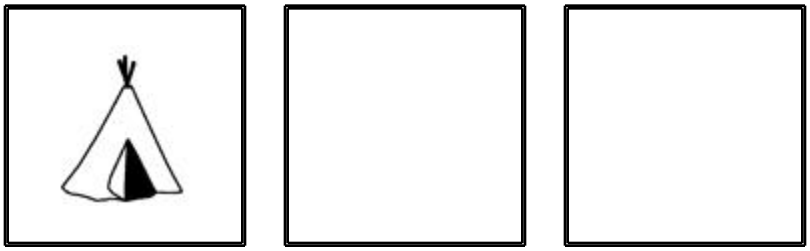

Draw the 3 pictures in the correct order:

Fill in the blanks with these numbers:
2, 5, 4

8 6

\- ☐ ☐

3 ☐

Fill in the blanks with these numbers:
7, 8, 2

8 ☐

\- 6 ☐

☐ 1

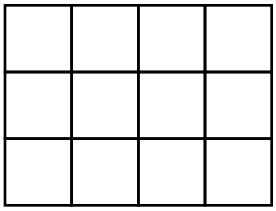

Color in $\frac{1}{4}$.

5 3
\+ 4 5

4 1
\- 3 1

5 7
\- 4 1

7 4
\- 3 0

3 5
\- 3 3

5 9
\- 2 0

- ○ cuatoin
- ○ cautoin
- ○ cutoin
- ○ caution

word root **bi** can mean **two** **bicycle, bifocals**

Name: _____

566 + 963	565 + 598	1,334 - 789	153 + 124	1,545 - 597
1,213 - 233	1,405 - 461	963 + 855	291 - 145	767 + 625
686 + 746	892 - 122	474 + 614	150 + 218	1,775 - 806
862 - 252	1,121 - 312	391 + 856	746 + 438	1,518 - 712
165 + 852	968 - 678	1,383 - 747	480 + 578	1,026 - 278
657 + 311	854 + 782	1,753 - 777	1,415 - 634	250 + 367
1,147 - 711	181 + 464	1,260 - 279	1,464 - 771	442 + 418

2
+ 9
□

+ 7
□

+ 5
□

- 3
□

+ 2
□

- 5

17
+ □
21

+ 6
□

+ 5

32
+ □
36

- □
29

Name: _____

twenty-four minus seven equals

9 - 1 = ___

1 + ___ = 9

___ - 10 = 4

15 - ___ = 12

Find three ways to make 11.

___ + ___ = 11

___ + ___ = 11

___ + ___ = 11

Write the numbers.

ten ___

thirteen___

seventeen___

$$\begin{array}{r} 9 \\ -\ 6 \\ \hline \end{array}$$

What is 27 less than 201?

4 tens, 9 hundreds

What number multiplied by four is twenty-four?

In ten hours it will be midnight. What time is it now?

170, _____, 204, 221, 238,

255, 272, 289

I, K, M, O, _____, S, U,

W, Y

6 more than 646

$$\begin{array}{r} 2\ 4\ 9 \\ -\ \ \ 3\ 7 \\ \hline \end{array}$$

If you know
86 + 10 = 96
Then what is 86 + 7?

Name: _____

There were 23 white rats in the cage at the pet store. Nathan bought 2 of the white rats. How many rats were left in the cage?

David bought 10 sea monkeys for $13.37. To the nearest dollar, how much did his purchase cost?

Guess what you have to do on the Name That Number app? You guessed it! You name the correct number. For 50 gold stars, here is the clue. The number rounded to the nearest 10 is 120. The ones digit is 1. Quick! If you can write the answer in 30 seconds, you get 15 bonus gold stars!

April just got a phone. The first day she got the phone she played for only 11 minutes. Every day after that she doubled how much time she played on her phone. On day 3 how long did she play on her phone?

4 + ☐ = 8 4 + ☐ = 6 10 + ☐ = 12 13 + ☐ = 15

Name: _____

56 + 78 =	37 + 42 =	49 + 30 =	31 + 13 =	52 + 54 =	32 + 44 =
□5 + □□ = 85	2□ + 65 = 91	□8 + 86 = 1□4	68 + 5□ = □18	8□ + □1 = 112	49 + □□ = 74
88 + 21 =	75 + 25 =	74 + 25 =	99 + 86 =	97 + 52 =	50 + 48 =
37 + □5 = □2	49 + 46 = □5	□6 + 5□ = 66	6□ + 78 = □40	6□ + 37 = □02	6□ + □2 = 127
26 + 43 =	68 + 22 =	83 + 52 =	33 + 81 =	83 + 99 =	65 + 74 =
3□ + □9 = □10	□6 + 9□ = □23	□6 + 7□ = 154	46 + 1□ = 62	□□ + □4 = 110	2□ + □2 = 96

Name: _____

9052	2523	4163	6755
- 5346	- 1663	- 3545	- 2764
8127	1381	4026	5979
- 8009	- 1135	- 1790	- 1772
3802	9452	4483	8602
- 3399	- 4113	- 1176	- 3527
4779	7949	6003	3774
- 3520	- 6318	- 4069	- 2661
9999	3116	9662	2348
- 8673	- 1784	- 1513	- 1658
2755	9779	8427	9239
- 1337	- 7611	- 1675	- 6780

Name: _____

Count by 3s.

_____

Draw ONE continuous line that touches every box ONCE.
Count by 3s. Find the box with the number 3. Move up, down, right, or left.
Keep counting until you reach 69. Do not move into a spot with a picture.

	6					
	3					
15				69		63

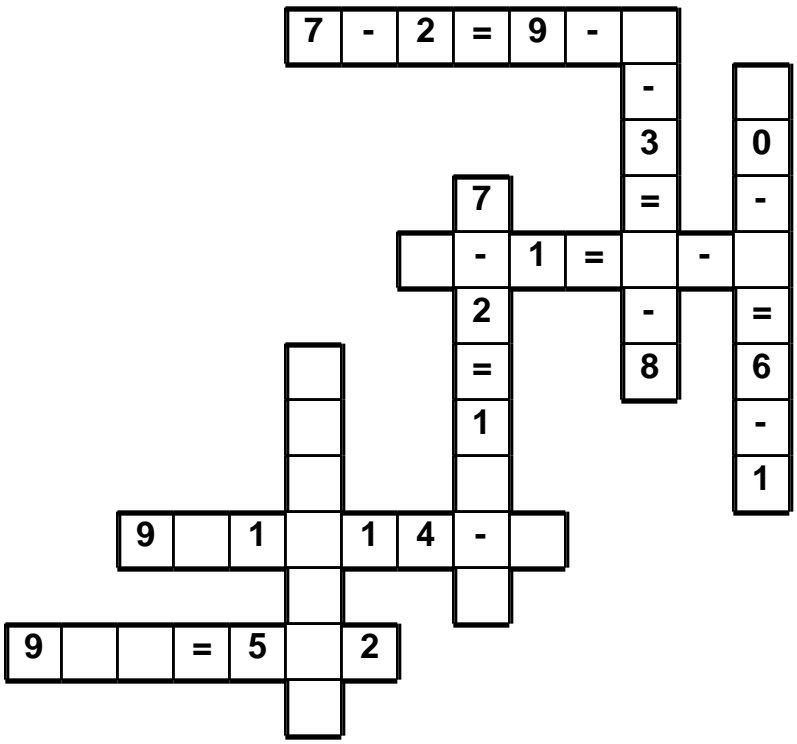

4 • 1 • 5 • 9 • 5 • 9 • - • 4 • 3 • - • = • 6 • 5 • 8 • - • 6 • - 0

Use the pieces above to help you fill in the runaway math puzzle.

Name: _____

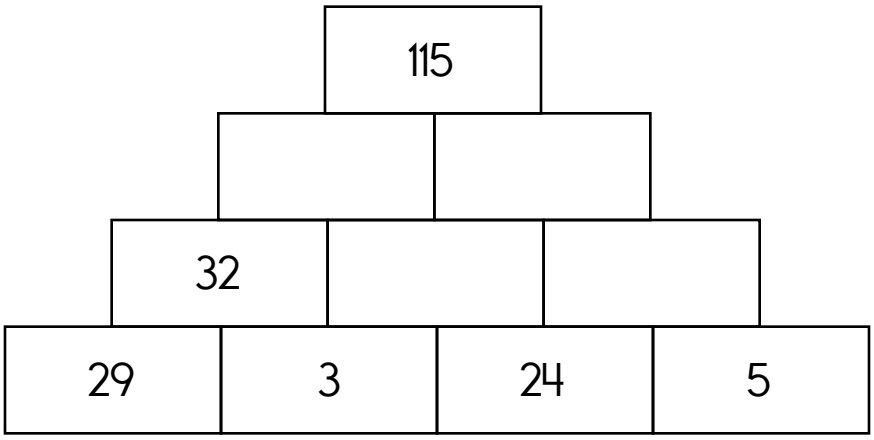

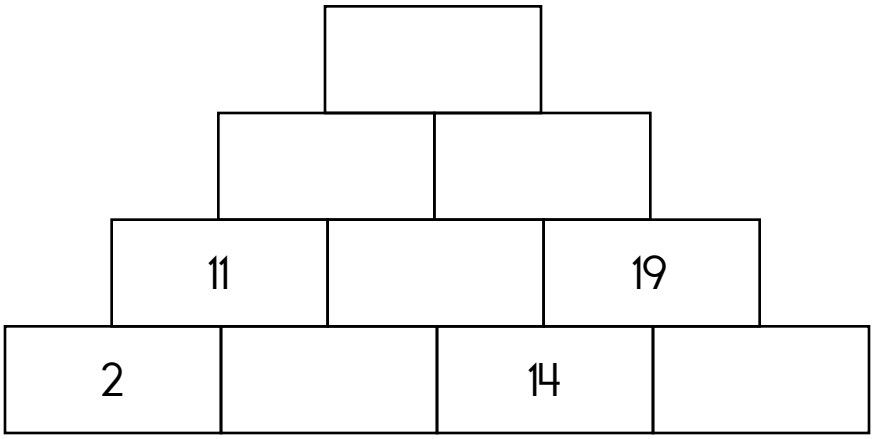

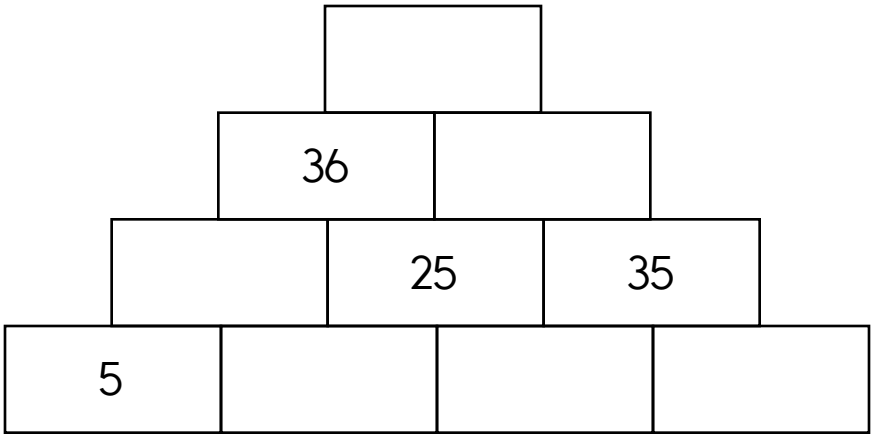

The block above is the sum of the two blocks below. Fill in the missing blocks.

Circle the even number.

19 17 6 11

9 3

11 + ☐ = 20

12 + ☐ = 15

60 - 6 = _____

Subscribe to Get Answer Keys

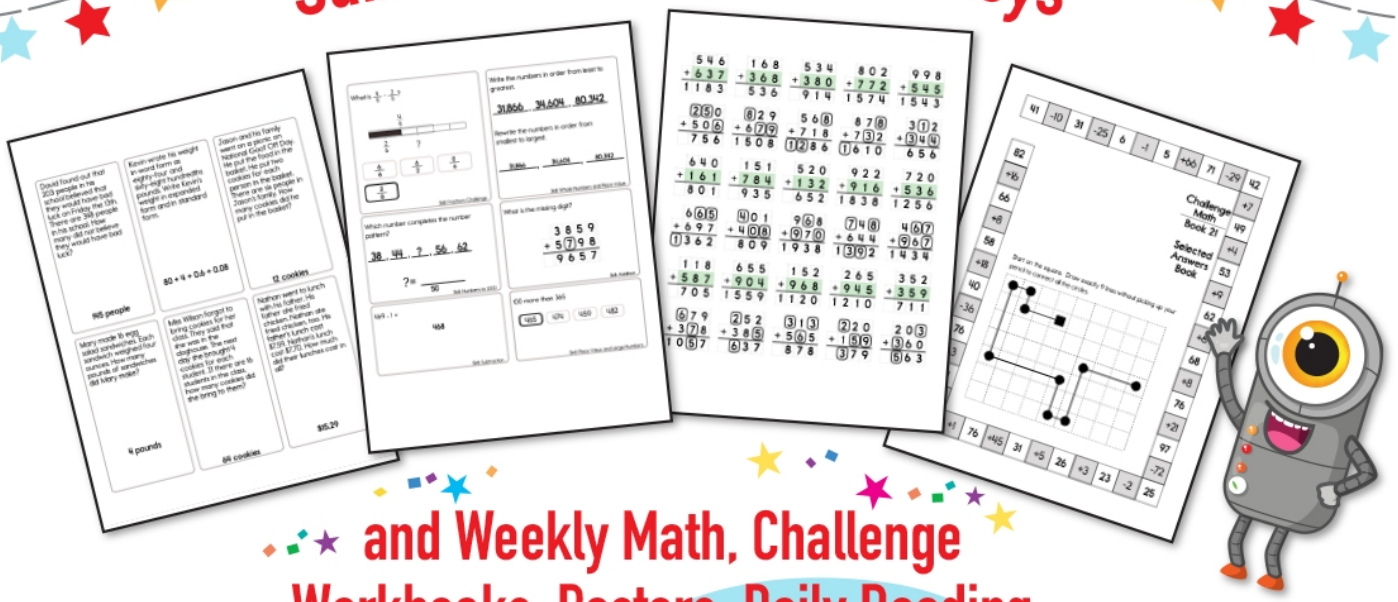

and Weekly Math, Challenge Workbooks, Posters, Daily Reading, and so much more!

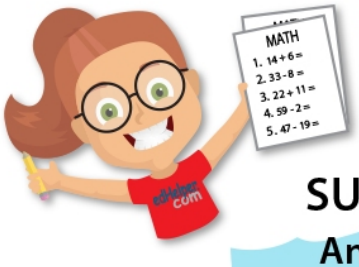

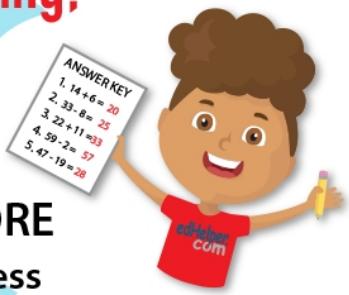

SUBSCRIBE TO RECEIVE EVEN MORE

Answer Keys • Effective Activities • Access to as many printables as you need!

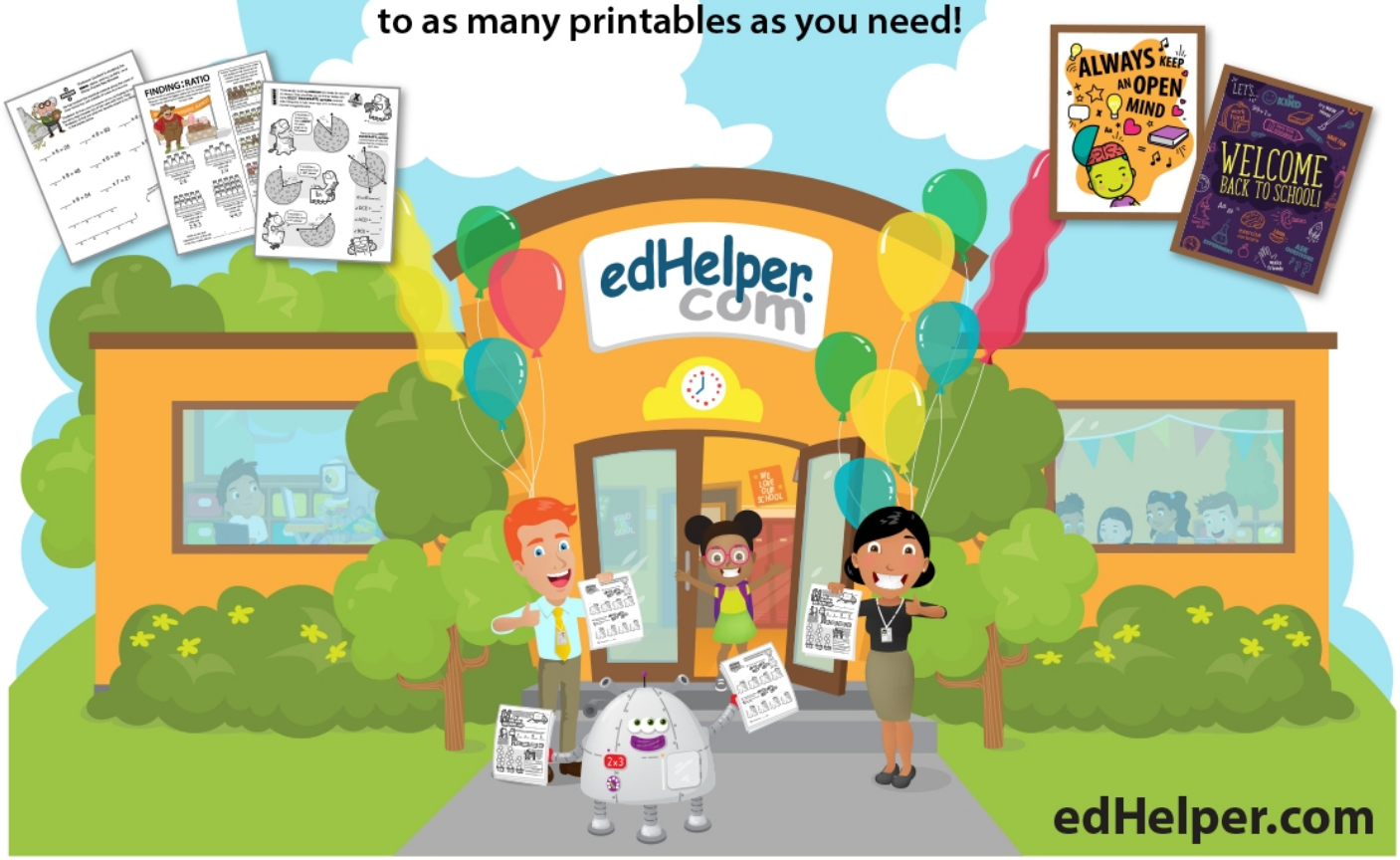

edHelper.com

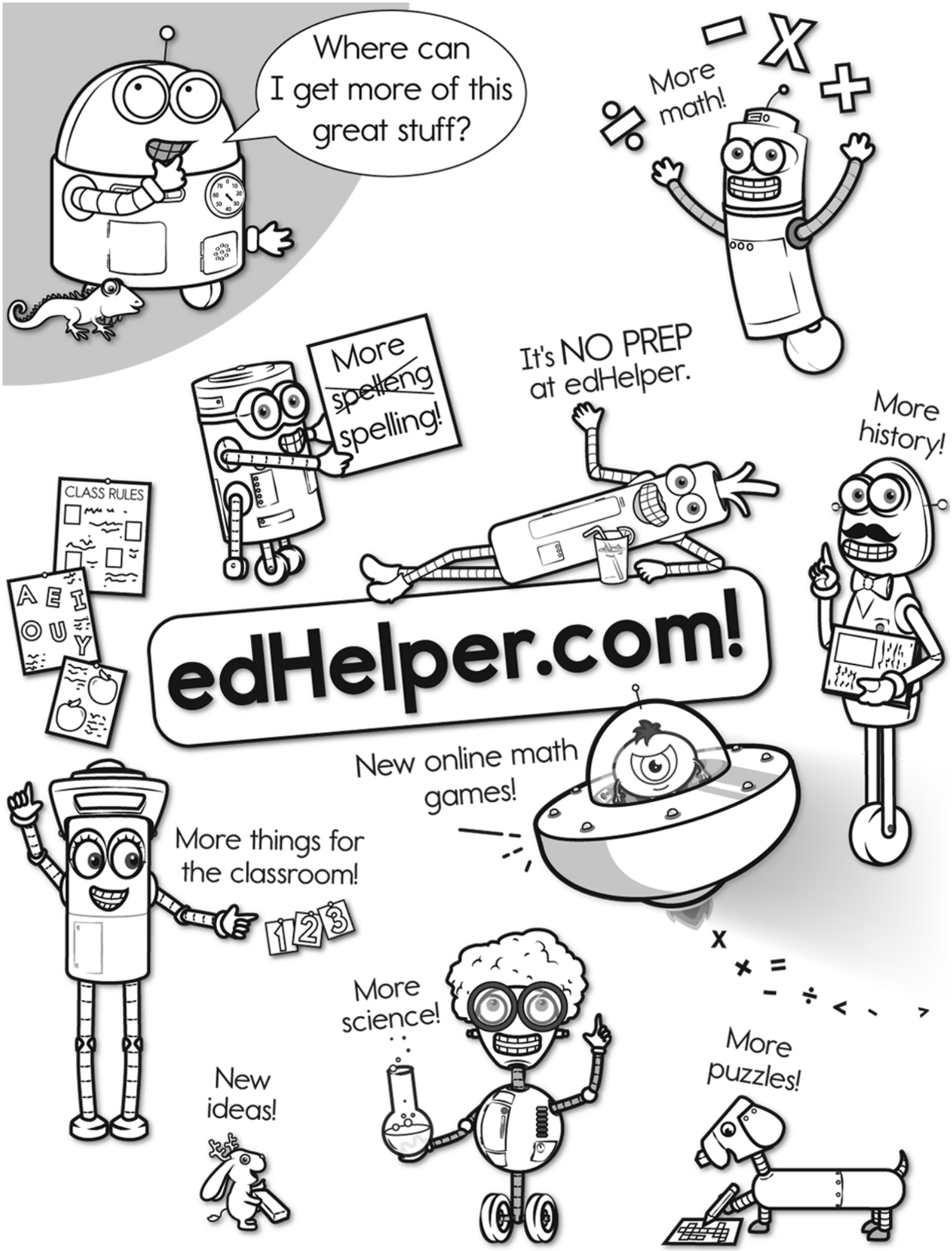
Where can I get more of this great stuff?
More math!
More spelleng spelling!
It's NO PREP at edHelper.
More history!
CLASS RULES
A E I O U Y
edHelper.com!
New online math games!
More things for the classroom!
1 2 3
More science!
More puzzles!
New ideas!

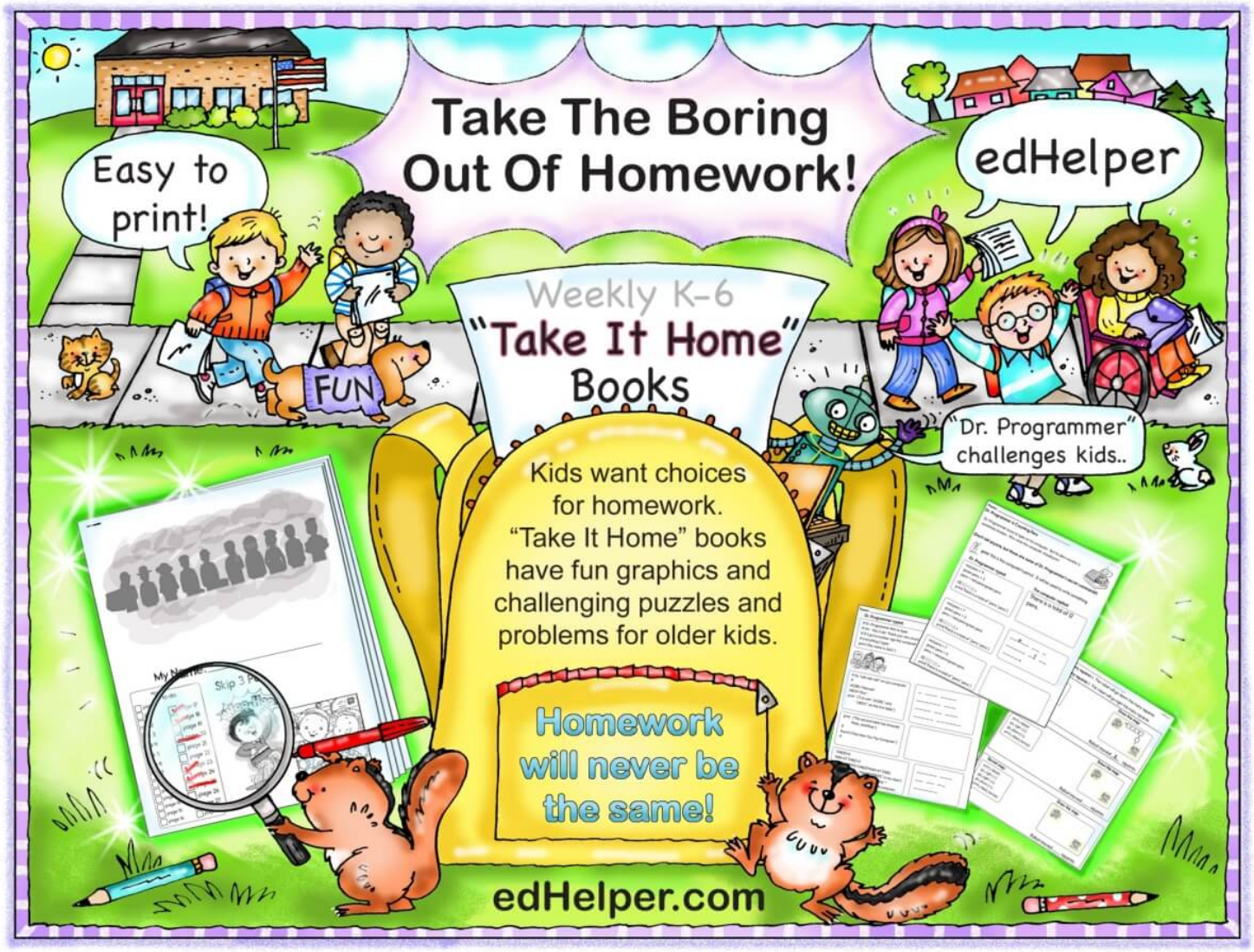
Take The Boring Out Of Homework!
Easy to print!
edHelper
Weekly K-6
"Take It Home" Books
FUN
"Dr. Programmer" challenges kids..
Kids want choices for homework. "Take It Home" books have fun graphics and challenging puzzles and problems for older kids.
Homework will never be the same!
edHelper.com