Name: _____

Complete each pattern, using the same rule. Write what the rule is.

28, 24, _____, _____, 12, 8, 4

68, 64, 60, 56, 52, 48, _____, _____, _____, _____

52, _____, _____, _____, 36, 32, 28, 24, 20, 16

_____, _____, 36, 32, 28, 24, 20, 16, _____

Complete each pattern, using the same rule. Write what the rule is.

_____, _____, 91, 108, 125, 142, 159, 176

37, 54, 71, _____, _____, _____, 139, 156

45, 62, 79, 96, _____, 130, 147, _____, _____, 198

_____, 85, 102, _____, _____, 153, 170, 187, 204, 221

Name: _____

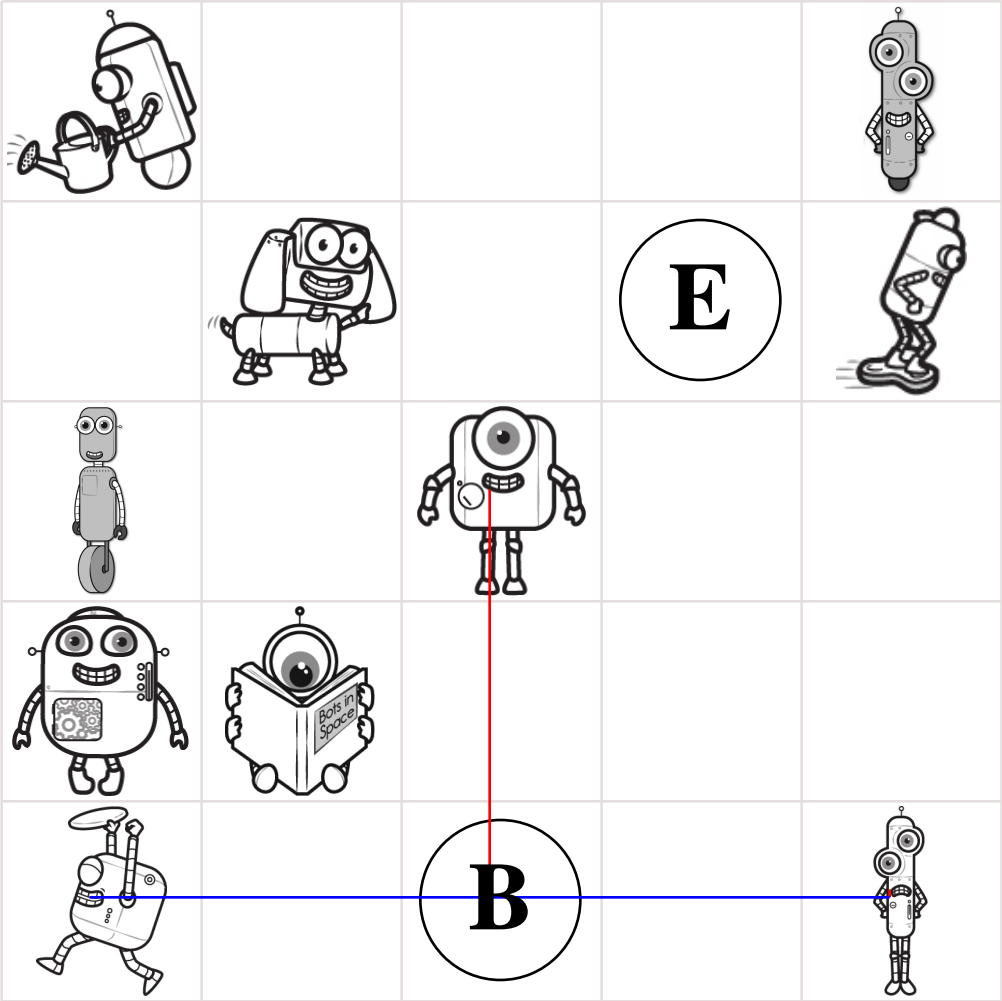

Pick up all of the robots from the game board. Start on the **B** circle. Do not pick up your pencil. Draw a line going left, right, up, or down. **Every line must end on a robot or the E circle. No stopping on an empty box.** Try to collect all the robots and finish your last line on the **E** circle. You can go through a robot more than once.

Part of the line has already been drawn for you.

Didn't get them all? That's ok. This was hard.

I missed _____ circle(s).

Name: _____

Adam has a huge teddy bear! It is fifty-four inches tall. Alex's teddy bear is only nineteen inches tall. How much taller is Adam's teddy bear than Alex's teddy bear?

Emma planted 36 rose bushes. Sixteen of them will have pink roses. The rest will have red roses. How many bushes will have red roses?

Leilani put 12 slices of pineapple in a bowl. She ate two slices. Her sister ate five slices. How many slices of pineapple were left?

Ava's mother made pecan tarts. She made 16 tarts. She gave Ava 3 tarts. She gave her friends 5 tarts. She gave Ava's brother 3 tarts. She gave Ava's father 2 tarts. How many tarts were left?

Write the words for each contraction.

isn't

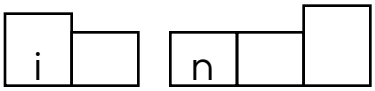

what's

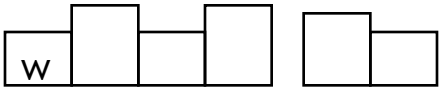

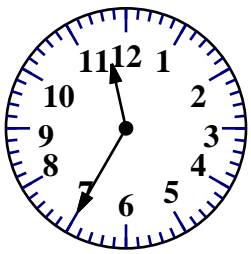

____ : ____

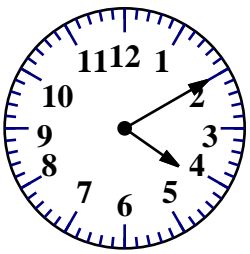

____ : ____

$$\begin{array}{r} 13 \\ -\ 12 \\ \hline \end{array}$$

$$\begin{array}{r} 1 \\ 2 \\ +\ 37 \\ \hline \end{array}$$

49 - 3 = _____

$$\begin{array}{r} 4 \\ 2 \\ +\ 5 \\ \hline \end{array} \qquad \begin{array}{r} 6 \\ 2 \\ +\ 4 \\ \hline \end{array}$$

ten less than 161

Name: _____

Cross off the number that does NOT belong.

14, 16, 18, 20, 22, 24, 25, 26

Why does _____ not belong in the pattern?

Cross off the number that does NOT belong.

45, 61, 77, 93, 109, 125, 130, 141, 157, 173, 189

Why does _____ not belong in the pattern?

Name: _____

Max delivers 24 newspapers. David delivers 35 newspapers. How many do they deliver in all?

Connor baked 12 cookies. He needs 24 in all. How many more cookies does he need?

There are 22 books on the shelf. Three books are about horses. How many books are not about horses?

Write an addition number sentence using the numbers 4, 3, and 7.

_____

83 + 10	37 - 32

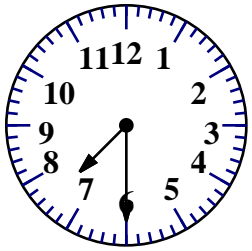

Adam had 90¢. He bought a toy truck. It was very ugly. It only cost 16¢. How much money does Adam have left?

____ : ____

nineteen

Circle the words.

grapeshallplotheelgetstandchateachfrogoldfarmeruse

graperanbackpackfrogdripmineshallhillstanddrinkeach

Name: _____

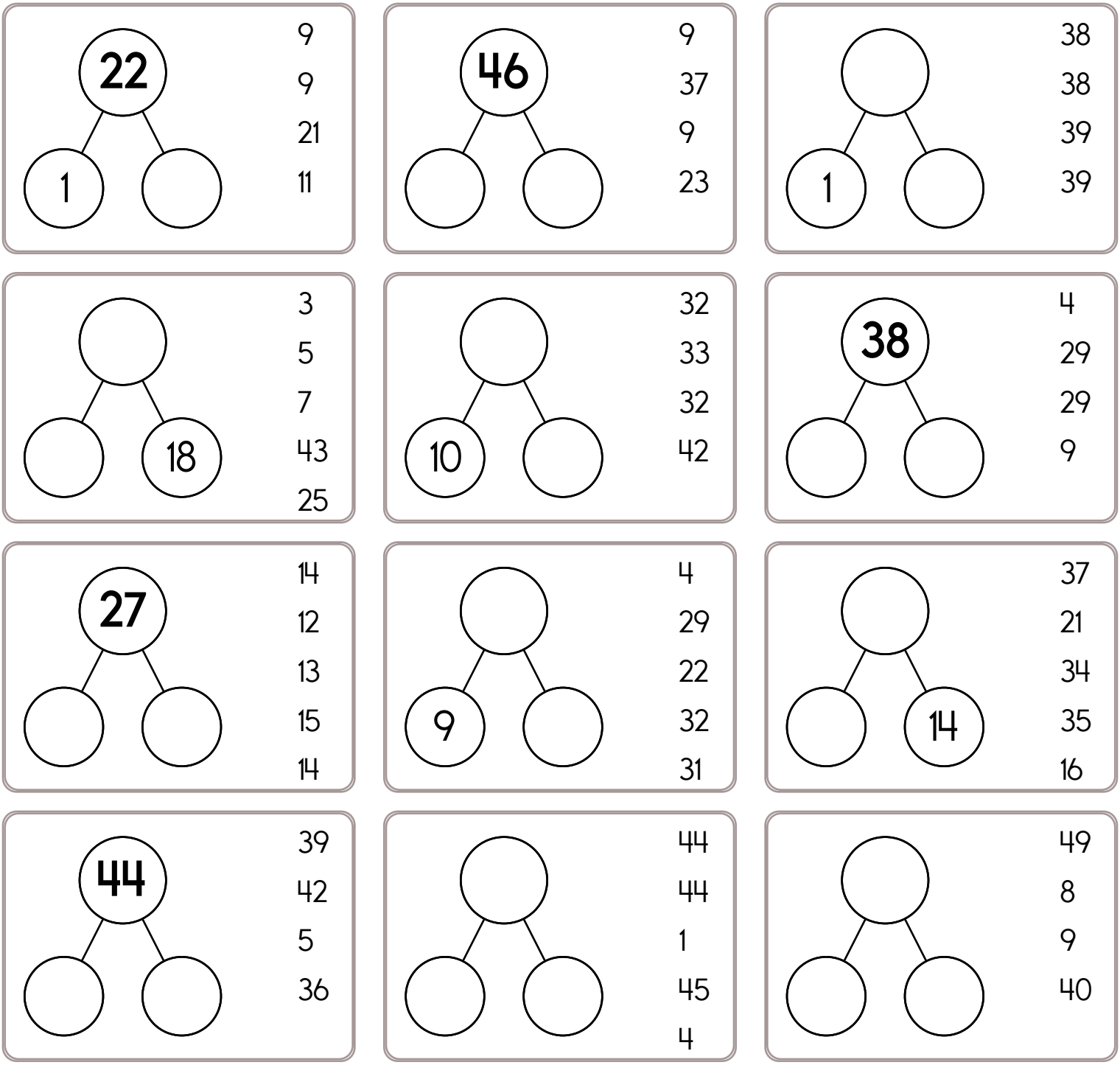

Pick from the numbers to complete each number bond.

Name: _____

Addition and Subtraction Within 20

12 + 8 = _____	16 + 2 = _____	17 - 1 = _____	15 + 4 = _____
17 - 12 = _____	18 - 6 = _____	10 + 7 = _____	18 - 6 = _____
16 - 9 = _____	7 + 11 = _____	18 - 16 = _____	18 - 16 = _____
2 + 16 = _____	18 - 7 = _____	19 - 15 = _____	19 - 7 = _____
16 + 4 = _____	16 + 3 = _____	17 - 10 = _____	7 + 11 = _____

2 + 16	18 - 16	3 + 16	19 - 3	4 + 16	20 - 16	6 + 12
18 - 6	10 + 7	17 - 10	11 + 7	18 - 7	16 + 4	20 - 16
13 + 7	20 - 7	8 + 12	20 - 12	5 + 12	17 - 12	7 + 12
19 - 7	15 + 4	19 - 15	1 + 16	17 - 1	14 + 4	18 - 4
9 + 7	16 - 9	12 + 7	19 - 12	7 + 12	4 + 16	17 - 12

17 - 1 = _____	14 + 4 = _____	12 + 7 = _____	19 - 3 = _____
17 - 12 = _____	20 - 12 = _____	20 - 12 = _____	19 - 15 = _____
20 - 16 = _____	7 + 10 = _____	17 - 10 = _____	20 - 16 = _____

Name: _____

Addition and Subtraction Within 20

20 - 12 = _____	12 - 8 = _____	18 - 6 = _____	19 - 15 = _____
12 - 6 = _____	12 - 12 = _____	13 - 12 = _____	12 - 6 = _____
12 - 3 = _____	12 + 6 = _____	12 - 10 = _____	19 - 7 = _____
5 + 12 = _____	12 + 3 = _____	20 - 12 = _____	12 - 1 = _____
19 - 3 = _____	12 - 2 = _____	12 - 11 = _____	20 - 16 = _____
6 + 12 = _____	12 - 12 = _____	12 + 8 = _____	18 - 7 = _____
17 - 10 = _____	20 - 7 = _____	12 + 3 = _____	15 - 12 = _____
19 - 12 = _____	12 + 2 = _____	15 - 12 = _____	17 - 12 = _____
12 - 10 = _____	12 + 7 = _____	12 - 9 = _____	19 - 12 = _____

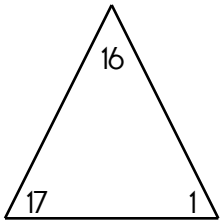

Fill in the blanks using numbers from the fact family.

☐ + ☐ = ☐

☐ + ☐ = ☐

☐ - ☐ = ☐

☐ - ☐ = ☐

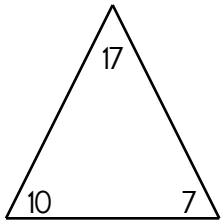

Fill in the blanks using numbers from the fact family.

☐ + ☐ = ☐

☐ + ☐ = ☐

☐ - ☐ = ☐

☐ - ☐ = ☐

Name: _____

96 + 62	91 + 72	50 + 69	63 + 56	84 + 76	24 + 14
□8 + 46 = 1□4	□6 + 8□ = 182	33 + 2□ = 56	83 + 6□ = □47	3□ + □4 = 123	□□ + 13 = 30
32 + 91	30 + 33	94 + 61	60 + 50	26 + 62	53 + 51
□0 + 9□ = 138	□3 + 6□ = 81	42 + 8□ = □30	1□ + □9 = 33	74 + □1 = □5	□□ + 86 = 108
67 + 12	96 + 73	61 + 19	37 + 78	14 + 61	59 + 91
1□ + □2 = 48	□1 + 73 = 1□4	□□ + 17 = 76	8□ + □2 = 93	55 + 86 = □□1	6□ + □0 = 156

Name: _____

What is missing?

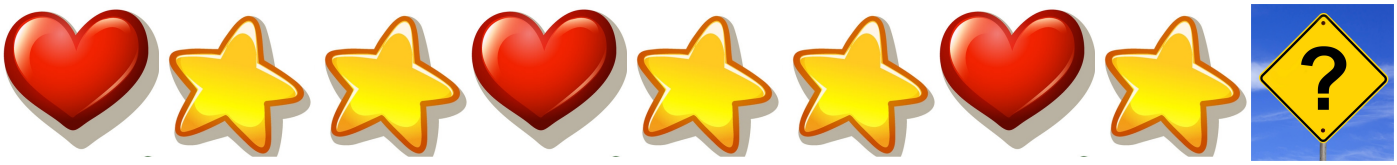

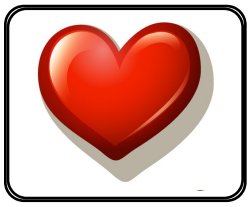

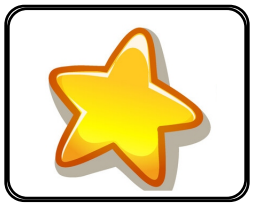

Skill: Patterns

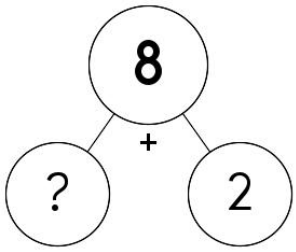

What is the missing number?

9 6 7 5

Skill: Addition and Subtraction

Six thousand eight hundred nine in standard form.

6,809

6 thousands, 8 hundreds, 9 ones

6000 + 800 + 9

Skill: Place Value and Large Numbers

_____ x 5 = 20

4 8 9 7

Skill: Multiply 3, 4, or 5

nine thousand forty

940 9,400 9,040

9,004

Skill: Place Value and Large Numbers

Name: _____

5 = 3 + 2	◯ = 8 + 8	◯ = 9 + 8	◯ = 3 + 1	◯ = 0 + 2
◯ = 3 + 1	◯ = 5 + 2	◯ = 0 + 0	◯ = 8 + 5	◯ = 2 + 2

20, 30, 40, 50, 60, 70,

_____, 90

April loves reading. She read 3 books this month. She plans to read 8 more. How many books will she read this month?

twenty-one minus eight equals

Draw 3 small squares.

Then color in some to show $\frac{1}{3}$.

There were twenty-five kids on the bus. At the first stop three kids got off. How many kids are still on the bus?

Emily has eight tickets to the middle school play. She gave Amanda a ticket. She gave two tickets to Sarah. How many tickets does Emily have left?

18 + ___ = 22

___ + 16 = 23

three plus seven equals

$$\begin{array}{r} 15 \\ +\ 10 \\ \hline \end{array}$$

Name: _____

3 + 3 0	◯ + 8 2	◯ + 1 0	◯ + 2 3	◯ + 8 2
◯ + 6 8	◯ + 0 7	◯ + 8 8	◯ + 4 5	◯ + 5 4

$$\begin{array}{r} 47 \\ +\ \ 1 \\ \hline \end{array}$$

C, G, _____, O, S, W

14 + 10 = ___

14 + 13 = ___

Jessica has 9 squishies. She has 5 red ones. The rest are yellow. How many squishies are yellow?

Write the numbers.

eleven ___

nineteen___

twenty-four___

7 - 2 = ___

2 + ___ = 7

Write these numbers in order from smallest to largest.

40, 19, 13, 104, 20

___, ___, ___, ___, ___

88 = __ tens + __ ones

68 = __ tens + __ ones

56 = __ tens + __ ones

40 = __ tens + __ ones

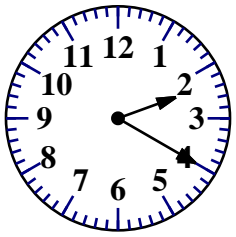

What time is it?

___:___

Name: _____

Each row, column, and box must have the numbers 1 through 4. The first box is done.

4	1	2	3
2	3		1
3			2

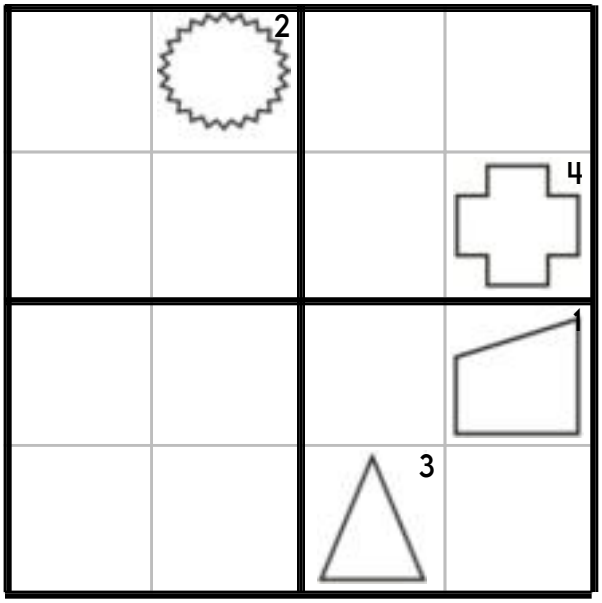

Each row, column, and box must have 4 different pictures.

Name: _____

1						
$\frac{1}{2}$	$\frac{1}{2}$					
$\frac{1}{3}$	$\frac{1}{3}$	$\frac{1}{3}$				
$\frac{1}{4}$	$\frac{1}{4}$	$\frac{1}{4}$	$\frac{1}{4}$			
$\frac{1}{5}$	$\frac{1}{5}$	$\frac{1}{5}$	$\frac{1}{5}$	$\frac{1}{5}$		
$\frac{1}{7}$	$\frac{1}{7}$	$\frac{1}{7}$	$\frac{1}{7}$	$\frac{1}{7}$	$\frac{1}{7}$	$\frac{1}{7}$

Compare.

$\frac{1}{7}$ ◯ $\frac{1}{4}$	$\frac{1}{3}$ ◯ $\frac{1}{5}$	$\frac{1}{2}$ ◯ $\frac{1}{7}$	$\frac{1}{5}$ ◯ $\frac{1}{2}$
$\frac{2}{5}$ ◯ $\frac{6}{7}$	$\frac{1}{3}$ ◯ $\frac{3}{4}$	$\frac{2}{3}$ ◯ $\frac{1}{2}$	$\frac{1}{2}$ ◯ $\frac{2}{4}$
$\frac{4}{7}$ ◯ $\frac{1}{4}$	$\frac{3}{7}$ ◯ $\frac{1}{2}$	$\frac{2}{4}$ ◯ $\frac{1}{3}$	$\frac{1}{2}$ ◯ $\frac{1}{3}$
$\frac{3}{5}$ ◯ $\frac{1}{2}$	$\frac{2}{4}$ ◯ $\frac{3}{5}$	$\frac{2}{7}$ ◯ $\frac{1}{5}$	$\frac{2}{3}$ ◯ $\frac{2}{7}$
$\frac{4}{5}$ ◯ $\frac{1}{2}$	$\frac{2}{4}$ ◯ $\frac{1}{5}$	$\frac{1}{5}$ ◯ $\frac{6}{7}$	$\frac{2}{3}$ ◯ $\frac{6}{7}$
$\frac{3}{4}$ ◯ $\frac{1}{2}$	$\frac{2}{3}$ ◯ $\frac{2}{4}$	$\frac{2}{7}$ ◯ $\frac{1}{2}$	$\frac{4}{5}$ ◯ $\frac{1}{3}$

Name: _____

Complete each pattern, using the same rule. Write what the rule is.

B, E, H, K, N, ___, T, W, Z

A, ___, ___, J, M, P, S, V, ___

Complete each pattern, using the same rule. Write what the rule is.

151, _____, _____, 109, 95, 81, 67, 53, 39

_____, _____, 128, _____, _____, 86, 72, 58

Name: _____

Cross off the number that does NOT belong.

16, 32, 48, 64, 66, 80, 96

Why does _____ not belong in the pattern?

Cross off the letter or number that does NOT belong.

1, 3, 1, 3, 1, 2, 2, 1, 3, 3, 1, 2, 2, 1, 3, 3

Why does _____ not belong in the pattern?

Name: _____

Eight is an even number.
yes no

Fifteen is an odd number.
true false

Read the word.
Clap your hand for each syllable.
How many syllables?

of

1 2 3

$$\begin{array}{r} 76 \\ -\ 54 \\ \hline \end{array}$$

Write the words into the boxes.

family • giving • animal • bottom • nickel • orange • sneeze • listen
number

100 more than 284

ten more than 706

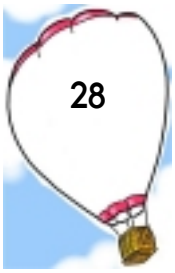

Write this number using words.

$$\begin{array}{r} 68 \\ -\ 31 \\ \hline \end{array}$$

twenty-nine

$$\begin{array}{r} 22 \\ +\ 77 \\ \hline \end{array}$$

- kuym
- cami
- came
- ceme

Write the words for each contraction.

you're [y] [ ] [ ] [a] [ ] [ ]

he's [h] [ ] [i] [ ]

$$\begin{array}{r} 28 \\ +\ 60 \\ \hline \end{array}$$

Write **fl** or **fr** to complete each word.

_____iend _____og

_____at _____ag

$$\begin{array}{r} 14 \\ +\ 75 \\ \hline \end{array}$$

$$\begin{array}{r} 22 \\ +\ 21 \\ \hline \end{array}$$

$$\begin{array}{r} 14 \\ -\ 11 \\ \hline \end{array}$$

word root **di** can mean **day** **diary**

Name: _____

```
  5
  9
+ 7
```

```
  33
+ 23
```

50 + 8 = _____

59 - 4 = _____

When you take 5 away from me, the answer is 4. What number am I?

_____

Circle the two numbers that make 16.

6	10	5
12	2	14
1	13	15	6
12	4	10	9
11	2	1	5
8	8	4	5
9	13	2	8	3
9	13	1	7	14

How many tally marks?

~~||||~~ |||

_____

100 less than 439

```
  60
- 10
```

Which word comes first in alphabetical order?

fish finish fist

fig fifty fishy

```
  96
- 73
```

Erin is losing her baby teeth. Last year she had 14 baby teeth. Four of her baby teeth fell out. How many baby teeth does she have left?

```
  96
- 71
```

```
  21
- 10
```

```
  53
- 20
```

```
  38
- 28
```

100 less than 312

```
  31
+ 64
```

Name: _____

57	33	84	80	56	86
- 2	- 2	- 7	- 8	- 7	- 9

98	72	14	32	44	92
- 5	- 2	- 6	- 4	- 4	- 9

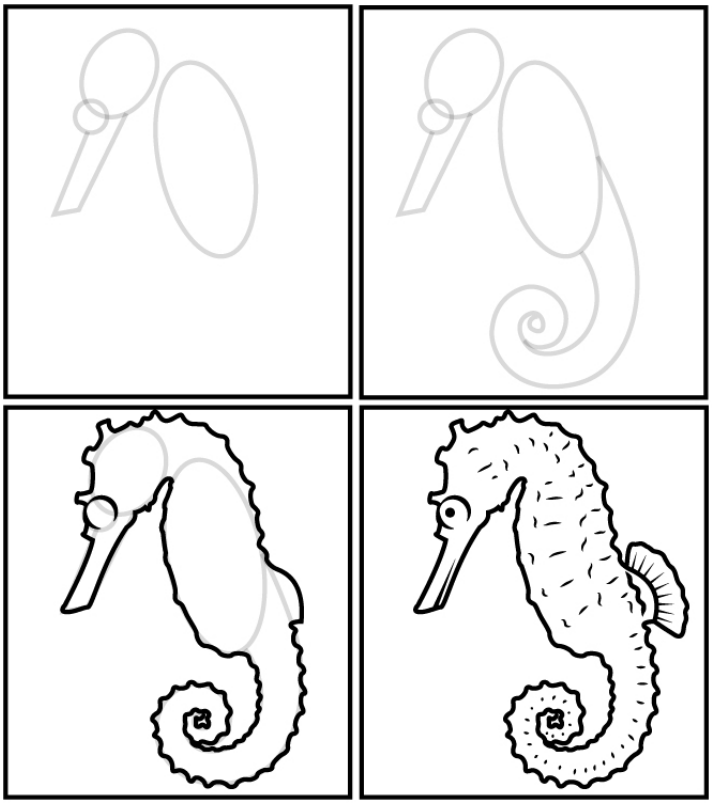

Draw it.
What can you add to your picture?

I added _____

72	83	39	97	21	24
- 6	- 1	- 4	- 3	- 7	- 2

Name: _____

26	99	35	94	71	34
- 5	- 8	- 6	- 1	- 3	- 2

42	31	61	80	50	88
- 1	- 9	- 8	- 6	- 4	- 4

38 - 7 =	16 - 2 =	13 - 1 =
84 - 9 =	25 - 8 =	85 - 7 =
82 - 9 =	82 - 2 =	90 - 1 =
41 - 8 =	12 - 8 =	68 - 4 =

64 - ___ = 55	22 - ___ = 14	23 - ___ = 19
27 - ___ = 25	46 - ___ = 39	54 - ___ = 47
30 - ___ = 22	92 - ___ = 87	82 - ___ = 74
79 - ___ = 77	35 - ___ = 32	56 - ___ = 47

86	74	18	21	22	70
- 2	- 2	- 9	- 6	- 9	- 3

Name: _____

82	29	82	20	49	21
- 4	- 5	- 6	- 9	- 2	- 8
48	52	80	80	81	93
- 9	- 6	- 5	- 9	- 1	- 2

38 - 4 =	90 - 8 =	93 - 4 =
52 - 5 =	95 - 9 =	36 - 6 =
11 - 7 =	81 - 9 =	95 - 5 =
51 - 6 =	49 - 9 =	83 - 8 =

___ - 7 = 77	93 - ___ = 90	60 - ___ = 59
___ - 7 = 63	___ - 1 = 14	___ - 1 = 40
32 - ___ = 26	86 - ___ = 85	66 - ___ = 64
___ - 6 = 67	___ - 5 = 30	21 - ___ = 18

56	37	44	71	41	49
- 6	- 5	- 8	- 7	- 2	- 6

Name: _____

Write your starting time.

[ ] : [ ]

63 - 1 = [ ]	50 - 8 = [ ]	27 - 2 = [ ]	
78 - 9 = [ ]	92 - 6 = [ ]	59 - 5 = [ ]	59 - 4 = [ ]
92 - 2 = [ ]	21 - 9 = [ ]	81 - 5 = [ ]	69 - 5 = [ ]
66 - 6 = [ ]	99 - 9 = [ ]	66 - 8 = [ ]	33 - 7 = [ ]
12 - 9 = [ ]	71 - 1 = [ ]	70 - 3 = [ ]	97 - 5 = [ ]
38 - 1 = [ ]	78 - 6 = [ ]	91 - 4 = [ ]	83 - 8 = [ ]
91 - 3 = [ ]	15 - 5 = [ ]	32 - 4 = [ ]	79 - 8 = [ ]
43 - 7 = [ ]	94 - 8 = [ ]	84 - 8 = [ ]	85 - 6 = [ ]
83 - 5 = [ ]	31 - 7 = [ ]	37 - 9 = [ ]	54 - 1 = [ ]
28 - 3 = [ ]	52 - 8 = [ ]	46 - 5 = [ ]	93 - 7 = [ ]
23 - 8 = [ ]	51 - 9 = [ ]	12 - 6 = [ ]	

Write your ending time.

[ ] : [ ]

Make your own equations.

15 - [ ] = [ ]	[ ] - 5 = [ ]
55 - [ ] = [ ]	[ ] - [ ] = [ ]
[ ] - 8 = [ ]	66 - [ ] = [ ]
[ ] - [ ] = [ ]	89 - [ ] = [ ]

Name: _____

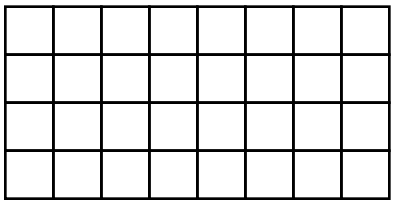

8 columns

4 rows

___ x ___ = 32

___ + ___ + ___ + ___ = 32

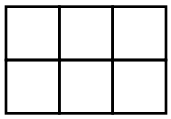

____ columns

____ rows

___ x ___ = ____

___ + ___ = ____

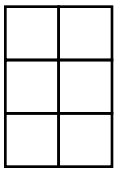

____ columns

____ rows

___ x ___ = ____

___ + ___ + ___ = ____

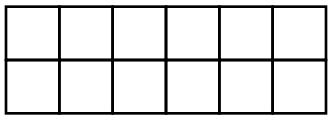

____ columns

____ rows

___ x ___ = ____

___ + ___ = ____

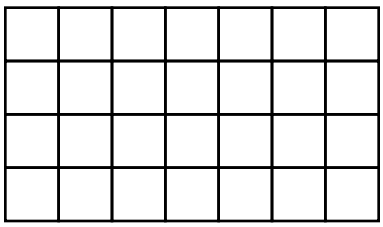

____ columns

____ rows

___ x ___ = ____

___ + ___ + ___ + ___ = ____

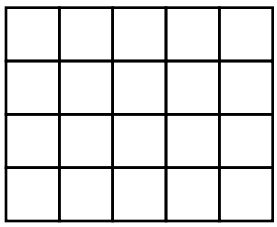

____ columns

____ rows

___ x ___ = ____

___ + ___ + ___ + ___ = ____

Name: _____

969
332
686
528

332 < 528 < 686 < 969

931
894
152
568

_____ < _____ < _____ < _____

898
984
138
971

_____ < _____ < _____ < _____

255
525
293
627

_____ > _____ > _____ > _____

Fill in the numbers.

	88
	98

	43

66	

84	

59	

	14

	22

31	

39	

25	

$$\begin{array}{r} 2 \\ 1 \\ +\ 9 \\ \hline \end{array}$$

$$\begin{array}{r} 55 \\ +\ 10 \\ \hline \end{array}$$

Write **gr** or **tw** to complete each word.

_____ass _____elve

_____ew _____enty

$$\begin{array}{r} 3 \\ 6 \\ +\ 8 \\ \hline \end{array}$$

$$\begin{array}{r} 41 \\ +\ 57 \\ \hline \end{array}$$

word root **equi** can mean **same or equal** **equation, equilateral**

Name: _____

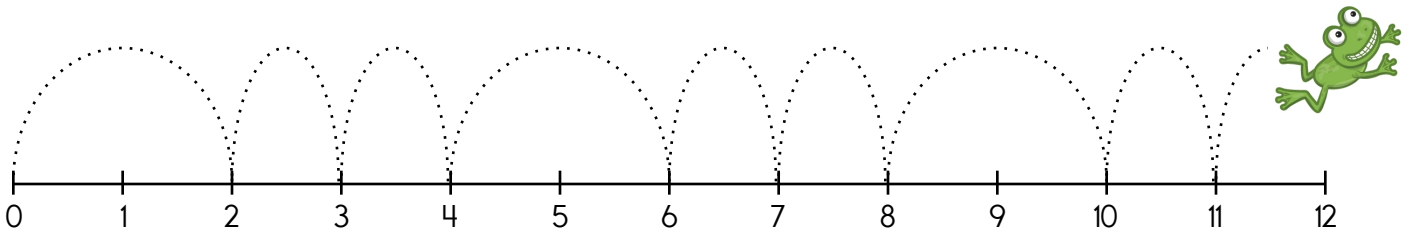

Look at the pattern. The frog will next go to number _____.

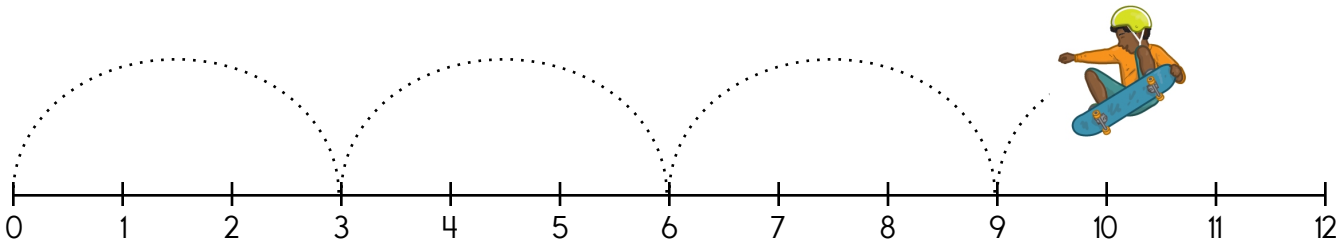

Look at the pattern. The skateboarder will next go to number _____.

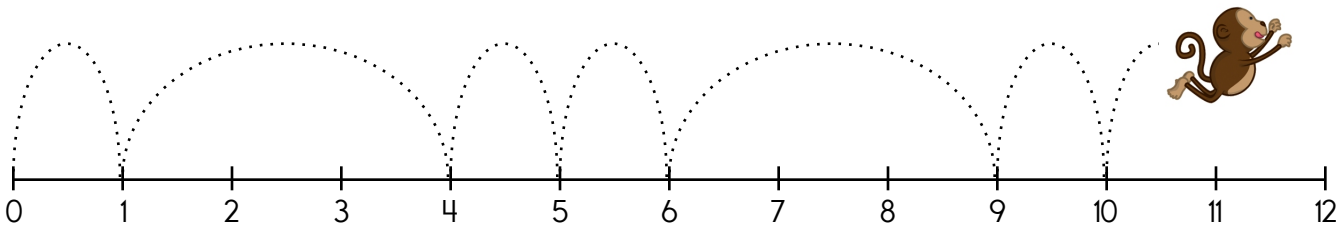

Look at the pattern. The monkey will next go to number _____.

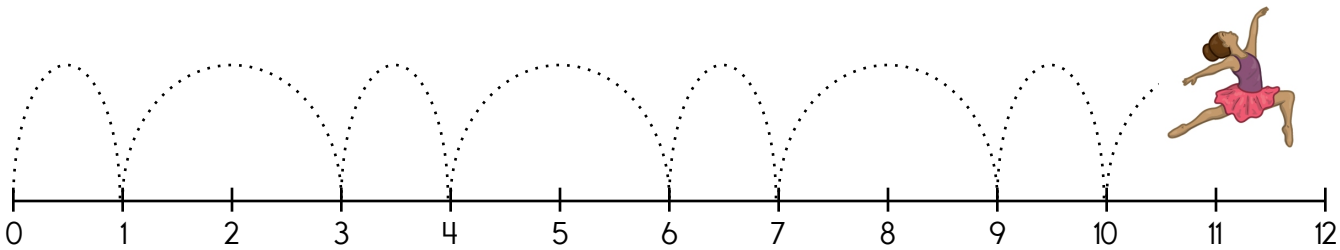

Look at the pattern. The dancer will next go to number _____.

8 + 1 + 2	7 tens and 4 ones	0 ____ 5
○ 15 ○ 11 ○ 13	○ 47 ○ 4 ○ 74	○ = ○ > ○ <

word root **form** can mean **shape** **formation, uniform**

Name: _____

Complete the pattern.

32 40 48 56 64 _____ _____ _____

1 2 3 4 5 _____ _____ _____

15 20 25 30 35 _____ _____ _____

14 21 28 35 42 _____ _____ _____

50 60 70 80 90 _____ _____ _____

9 18 27 36 45 _____ _____ _____

- ○ crackir
- ○ crockor
- ○ cracker
- ○ crackor

48 - 18 = _____

$$\begin{array}{r} 81 \\ 67 \\ +\ 34 \\ \hline \end{array}$$

$$\begin{array}{r} 90 \\ -\ 17 \\ \hline \end{array} \qquad \begin{array}{r} 81 \\ -\ 52 \\ \hline \end{array}$$

Subscribe to Get Answer Keys

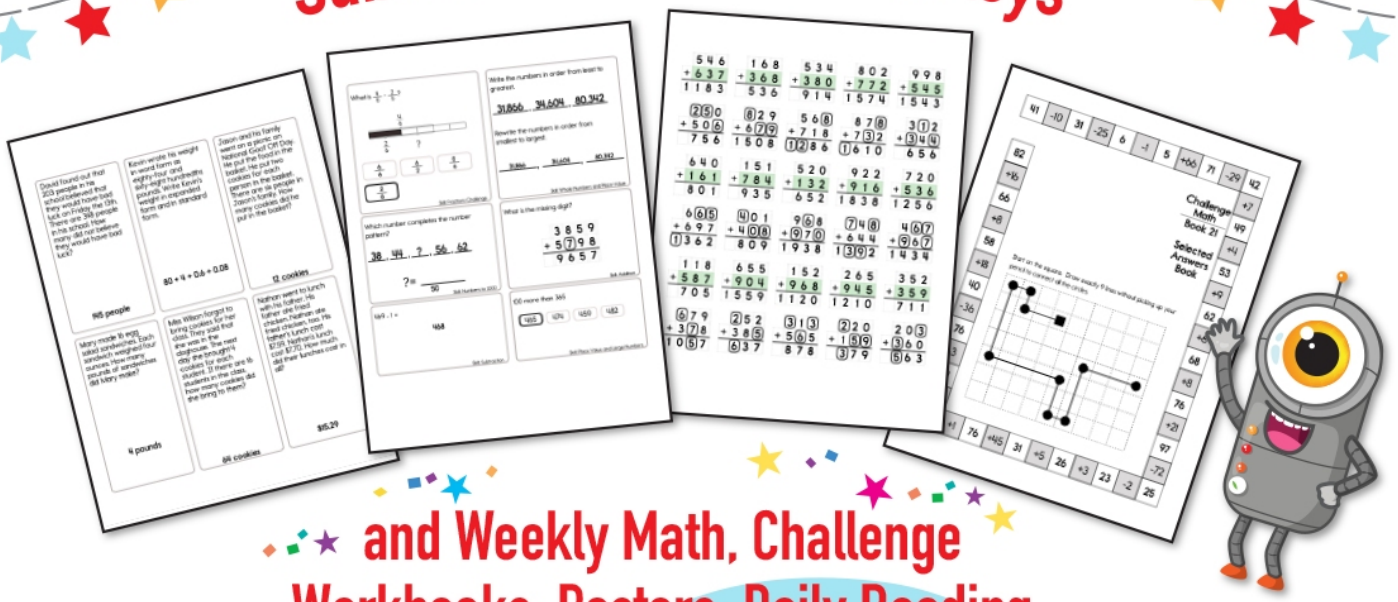

and Weekly Math, Challenge Workbooks, Posters, Daily Reading, and so much more!

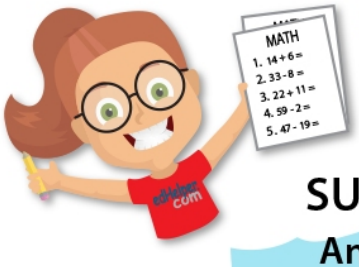

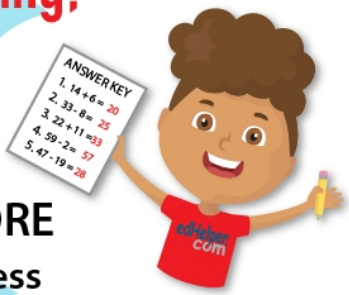

SUBSCRIBE TO RECEIVE EVEN MORE

Answer Keys • Effective Activities • Access to as many printables as you need!

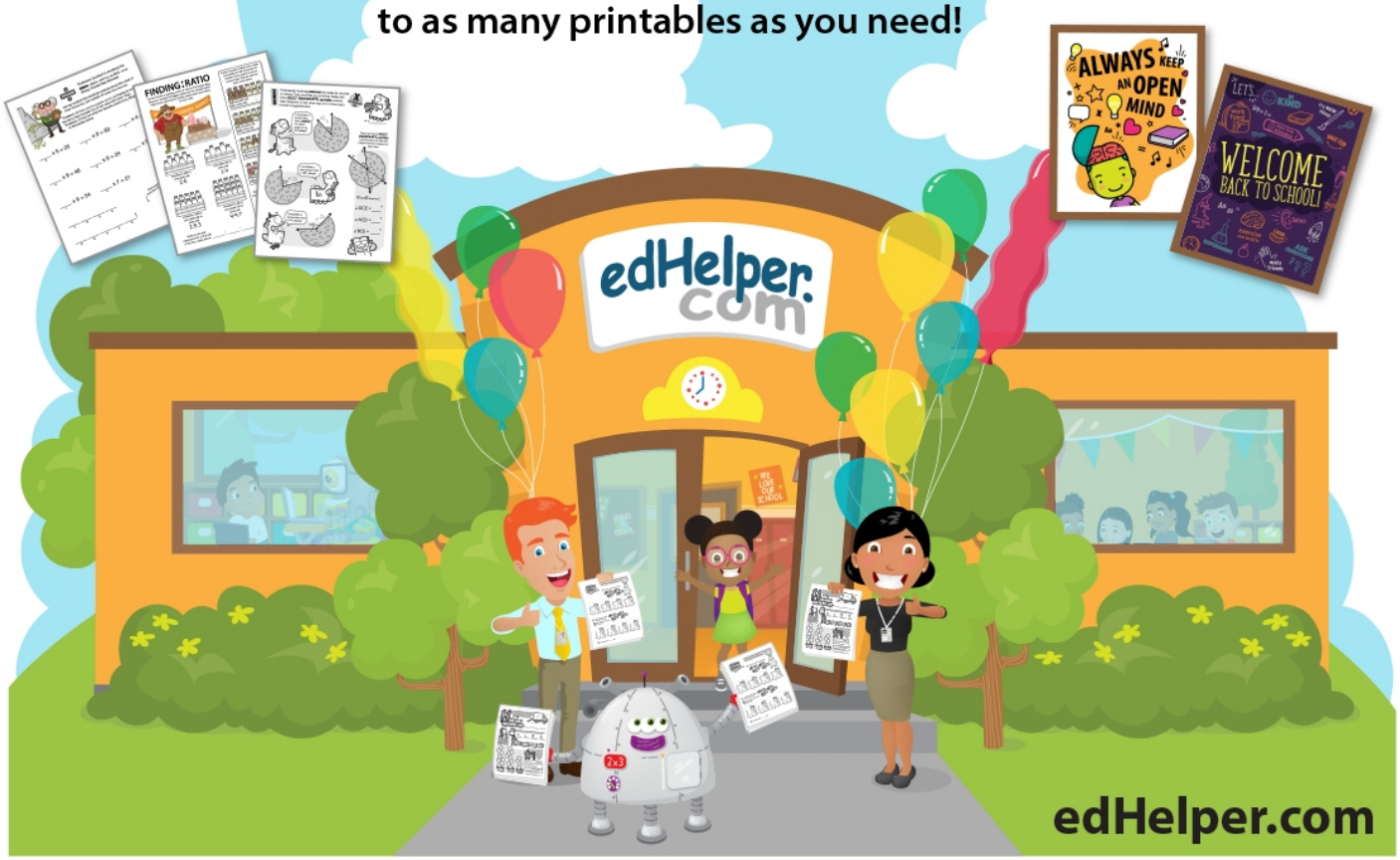

edHelper.com

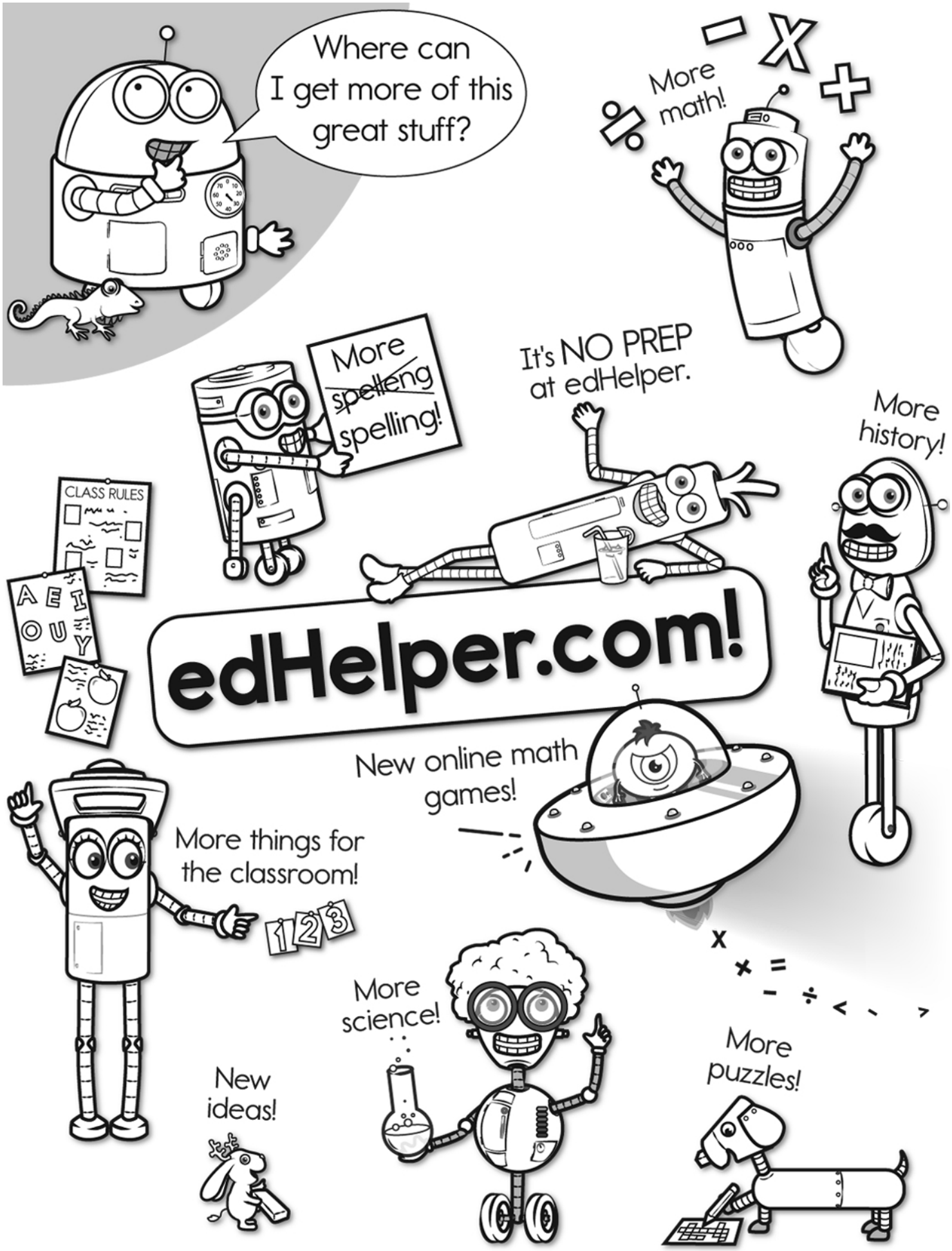
Where can I get more of this great stuff?
More math!
More spelleng spelling!
It's NO PREP at edHelper.
More history!
CLASS RULES
A E I O U Y
edHelper.com!
New online math games!
More things for the classroom!
1 2 3
More science!
More puzzles!
New ideas!

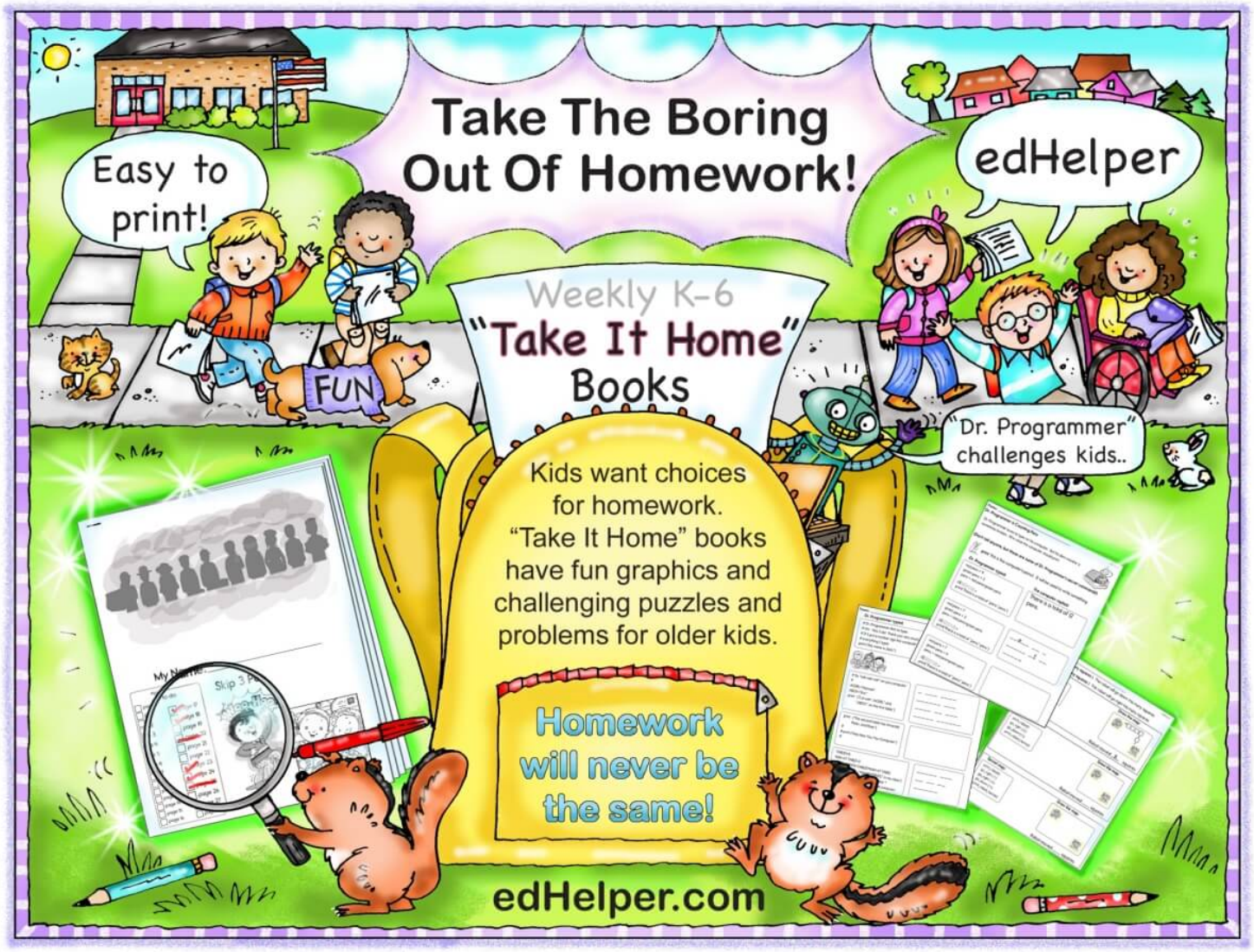
Take The Boring Out Of Homework!
Easy to print!
edHelper
Weekly K-6
"Take It Home" Books
FUN
"Dr. Programmer" challenges kids..
Kids want choices for homework. "Take It Home" books have fun graphics and challenging puzzles and problems for older kids.
Homework will never be the same!
edHelper.com