Name: _____

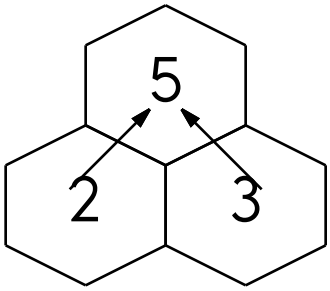

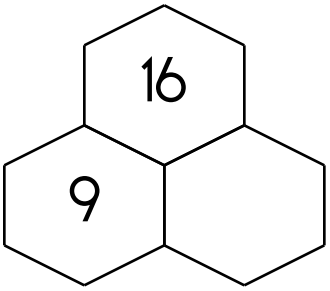

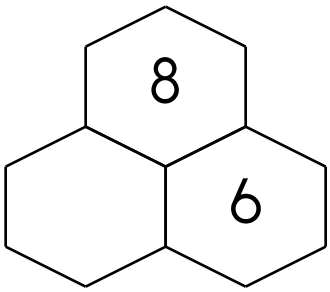

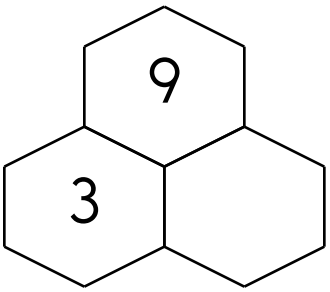

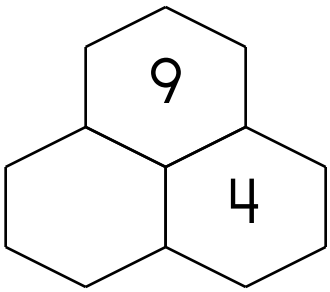

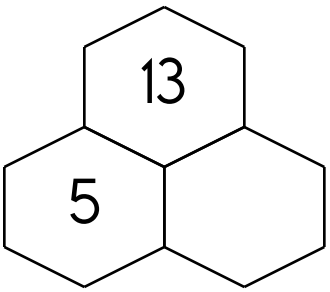

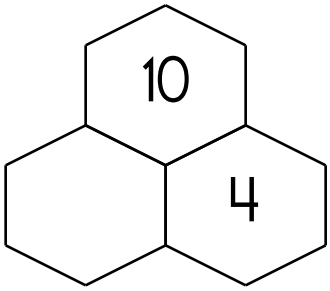

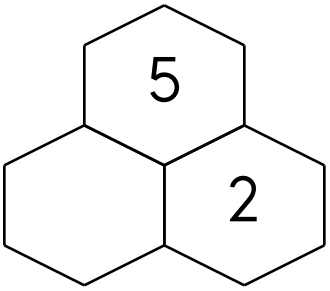

Fill in the blanks by adding the two numbers below each hexagon.

What is ten more than 77?

D, H, L, P, _____, X

$$\begin{array}{r} 16 \\ -\ 5 \\ \hline \end{array}$$

word root **de** can mean **from or down** **deceleration, description, destruct**

Name: _____

Daniel has 11 friends. Chris has 8 friends. Which boy has an odd number of friends?

Mrs. Brown sold 8 apple pies. Anna sold 5 cherry pies. How many pies were sold in all?

Megan went fishing. She caught 3 big fish. She caught an old shoe. She caught 4 little fish. She caught 2 more big fish. How many fish did she catch in all?

Amy wrote eight poems. Nathan wrote five poems. How many more poems did Amy write?

Mrs. Hernandez made butterscotch pudding. She put it in 11 cups. David and his twin brother each ate 1 cup. David's father ate 3 cups. How many cups of pudding were left?

Miss Glenn has 8 girls and 11 boys in her class. How many students does she have in all?

Write the missing letter to spell **have**.

hav_ ha_e _ave

Write the missing sign.

12 ___ 10 = 22

Name: _____

Get a fidget spinner! Spin it.

I needed to spin _____ time(s) to finish.

6 + 1 = ___

7 + 1 = ___

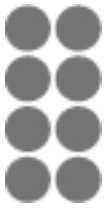

How many?

Circle all the ways to make 7.

5 + 4	3 + 4	1 + 6
2 + 5	4 + 4	7 + 1
7 + 2	3 + 5	3 + 3

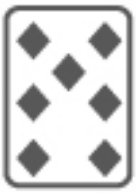

How many?

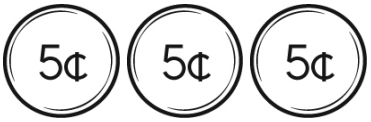

How much is this?

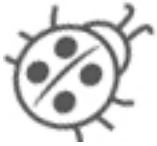

How many dots on the bug?

Which shows the equation four plus six equals ten?

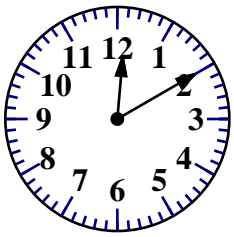

What time is it?

___:___

Circle the odd numbers.

1 77 23

6 42 35

19 454 218

In three years April will be in the eighth grade. What grade is she currently in?

H, _____, H, K, H, K, H, K,

H, K, H, K

38, ____, ____, 41, ____, 43, ____

Which number should replace the third blank?

Name: _____

Spin again.

I needed to spin _____ time(s) to finish.

10, 12, 14, 16, _____, 20, 22, 24

27, ____, ____, 30, ____, 32, ____

Which number should replace the first blank?

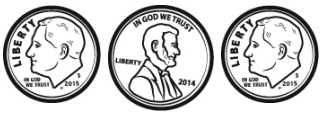

How much is this?

Write the number that is 1 more.

11 ___

69 ___

76 ___

3 tens + 0 ones

Write these numbers in order from largest to smallest.

5, 13, 11

___, ___, ___

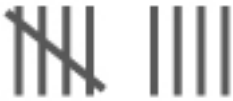

How many?

Circle the third letter.

4, 9, A, 4, B, F, 3, D, 7, X, R, 1, 4, 3, Z, X, 5, R

What is ten less than 84?

Circle the fifth number.

4, 4, B, A, 7, X, 5, Z, 9, 2, D, R, 8, F, 7, 6, F

12, 14, 16, _____, 20, 22, 24, 26

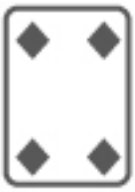

How many?

Name: _____

Justin went on a frog hunt. He caught eight frogs before school and four frogs after school. How many did he catch in all?

8 + 4 = ____

He caught _____ frogs.

April had six dimes. She spent two dimes. How many dimes does she have now?

6 - 2 = ____

She has _____ dimes now.

At the parade, Megan picked up two pieces of gum. She also picked up six lollipops. How many pieces of candy did Megan pick up in all?

2 + 6 = ____

She picked up _____ pieces of candy.

Circle the greater number.	Circle how you know.	Fill in the numbers.
59 53	tens ones	_____ is greater than _____ . _____ > _____
64 29	tens ones	_____ is greater than _____ . _____ > _____
99 91	tens ones	_____ is greater than _____ . _____ > _____

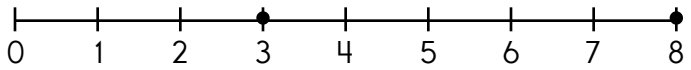

Max has three pennies. He also has three quarters. How many coins does he have in all?

____ + ____ = ____

He has _____ coins.

8 - ____ = 3

nine	3 + 9	8 - 5

- ○ come
- ○ cme
- ○ comi
- ○ kum

Name: _____

Amanda had nine apples. April had two apples. How many more apples did Amanda have?	Kevin hit the ball 9 times. Hunter hit the ball 10 times. How many times did they hit the ball in all?	Kathleen had 17 pennies. She gave Molly 5 pennies. How many pennies did Kathleen have left?

Write a word that has the same vowel sound. Draw a picture of your word.

ē 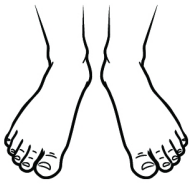 feet	ĕ 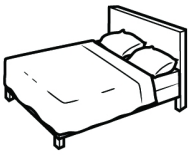 bed
_____	_____
_____	_____

Name: _____

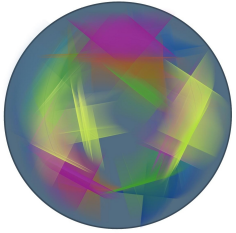

Wendy is the school bus driver and has three stops. She picks up 2 kids at her first stop and 5 kids at her second stop. If everyone is going to school and she picks up 12 kids every school day, how many kids will she pick up at her last stop?

_____ kids

If you add 1 to a secret number, the answer is 5.

What is the secret number?

One more than four is _____.

Four more than _____ is ten.

_____ more than three is nine.

Hint: Finish the sentences by spelling the number.

April is playing a fun game called Pets World where she takes care of pets. April has too many pets! So she decided to give 8 of them away. She gave some to Pam and some to Jessica. Pam got 2 more pets from April than Jessica did.

How many pets did April give Pam?

How many pets did April give Jessica?

Jenna has some squishies. She decided to give one of them to Amanda. She also gave two squishies to Rose. She still has five squishies left.

How many squishies did Jenna have before giving any away?

_____ squishies

Name: _____

What number is the little or hour hand on?

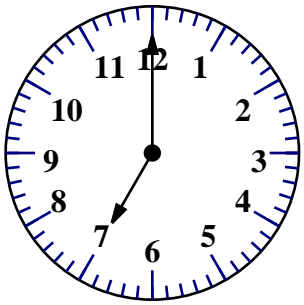

Count and then write the number.

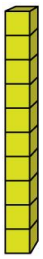

How do you spell 7?

zero, one, two, three, four, five, six, seven, eight, nine, ten

What number comes after six?

zero | four | three | seven

Draw a line to match each problem with the same answer.

4	3
three	eight
8	four

Name: _____

Which number completes the number pattern?

2 , 4 , 6 , ?

8 6 3 10

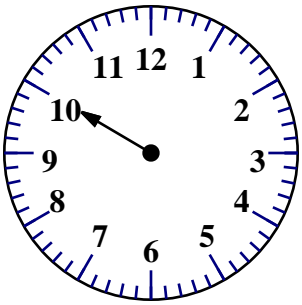

What number is the little or hour hand on?

Draw a line to match each problem with the same answer.

8	3
three	eight

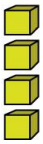

How many?

5 0 4 2

How do you spell 6?

five six four two

Name: _____

Mental Math

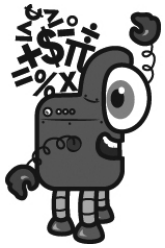

— #1 —

❖ Start with the number of days in December. **31**

❖ Subtract 9.

9 4 2 5 7 7 2 2 8 3 (Circle your answer to double check you are correct.) _____

❖ Double that number.

6 0 2 0 1 4 4 1 8 8 _____

❖ Divide that number in half.

2 2 6 8 7 6 4 0 1 2 _____

❖ Round that number to the nearest ten.

9 8 3 2 0 7 2 3 1 1 _____

❖ Add 5.

3 4 1 4 9 8 6 2 5 0 _____

❖ Find the square root.

4 5 2 5 1 5 6 5 5 1 _____

❖ Add 47.

4 7 5 2 6 2 7 5 3 8 _____

Name: _____

nineteen ___19___

twenty _____

three _____

zero _____

twenty _____

seventeen _____

16 _____sixteen_____

20 _____

0 _____

5 _____

12 _____

20 _____

____ + 6 = 16

0 + 9 = ____

10 and ____ make 10.

0 and 8 make ____.

____ and 7 make 7.

10 + ____ = 15

1 more than 11 is ____

2 more than 5 is ____

5 more than 14 is ____

8 more than 6 is ____

6 more than 0 is ____

9 more than 13 is ____

____ more than 7 is 10

2 more than ____ is 20

1 more than ____ is 12

____ more than 3 is 12

7 more than ____ is 9

8 more than ____ is 22

____ is less than 8.

____ is greater than 19.

There are ____ tens in 14.

There are ____ ones in 08.

____ is 0 more than 31

Name: _____

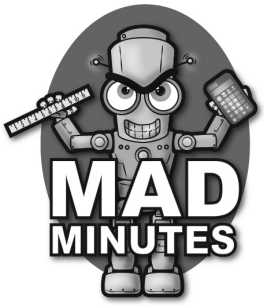

8 + 6 =	2 + 6 =	7 + 7 =	4 + 9 =	8 + 4 =	2 + 5 =	6 + 3 =	7 + 4 =	6 + 5 =
2 + 6 =	9 + 7 =	8 + 3 =	2 + 8 =	8 + 4 =	8 + 6 =	4 + 5 =	6 + 7 =	4 + 3 =

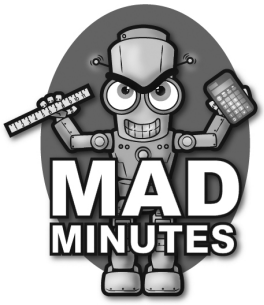

2 + ___ = 8	3 + ___ = 12	___ + 4 = 8
___ + 7 = 12	___ + 5 = 8	___ + 3 = 8
8 + ___ = 12	2 + ___ = 5	2 + ___ = 4
3 + ___ = 11	___ + 5 = 8	___ + 8 = 12

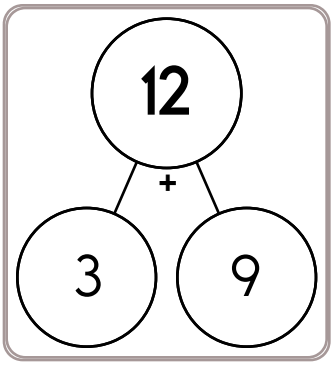

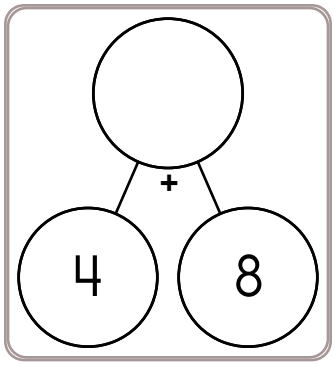

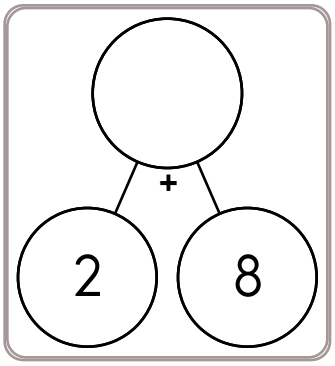

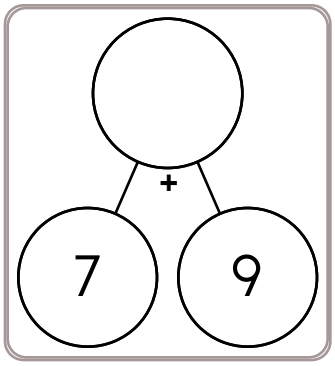

9 + 9 =	3 + 2 =	7 + 7 =
7 + 6 =	3 + 3 =	2 + 4 =
2 + 3 =	8 + 8 =	5 + 4 =
6 + 5 =	9 + 7 =	7 + 5 =

Name: _____

2 + 8 =	9 + 6 =	7 + 5 =	4 + 9 =	3 + 5 =	2 + 9 =	5 + 2 =	6 + 3 =	2 + 3 =
6 + 4 =	4 + 8 =	6 + 9 =	9 + 8 =	9 + 4 =	7 + 8 =	7 + 9 =	9 + 1 =	2 + 5 =
7 + 6 = □3	1 + □ = 3	4 + □ = 6	6 + 2 = 8	9 + 7 = □6	3 + □ = 10	5 + □ = 6	1 + □ = 4	2 + 7 = 9
□ + 4 = 11	2 + □ = 6	8 + 5 = □3	8 + 9 = □7	□ + 9 = 10	8 + □ = 15	6 + □ = 14	1 + 1 = 2	3 + □ = 4
3 + 6 = 9	□ + 7 = 14	1 + 4 = 5	□ + 4 = 7	4 + □ = 10	□ + 7 = 12	□ + 5 = 9	8 + □ = 11	8 + □ = 14
1 + 5 = 6	6 + □ = 7	5 + 3 = 8	3 + □ = 12	5 + □ = 14	7 + 1 = 8	□ + 5 = 10	8 + □ = 9	□ + 8 = 13

Name: _____

Draw a slide of the shape by moving the shape 1 dot to the left and 3 dots up.

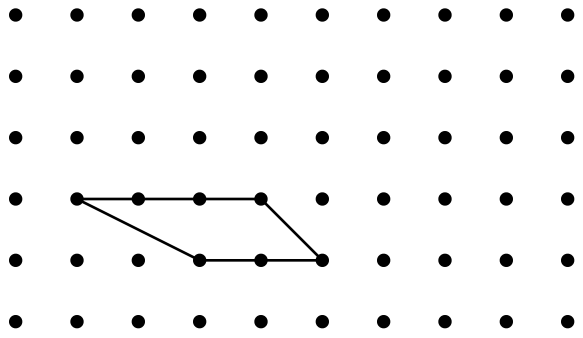

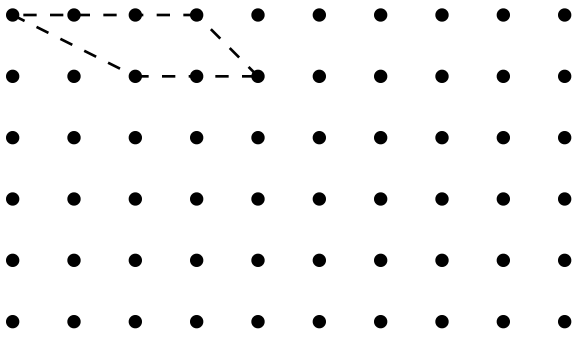

Draw a slide of the shape by moving the shape 3 dots to the left and 3 dots down.

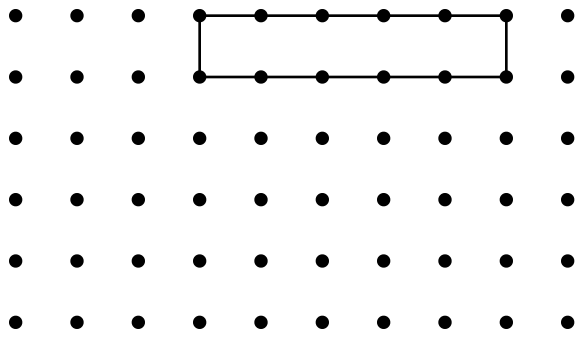

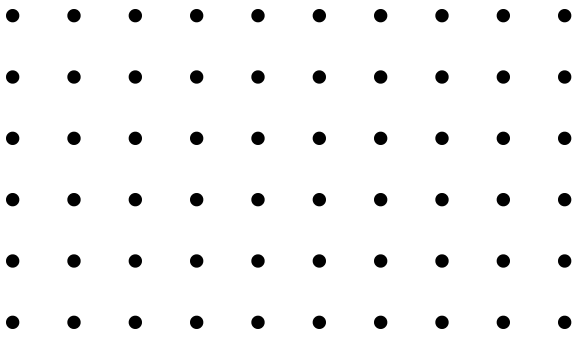

Draw a slide of the shape by moving the shape 3 dots to the left and 1 dot up.

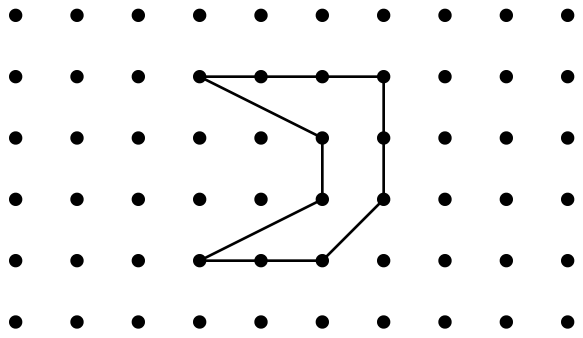

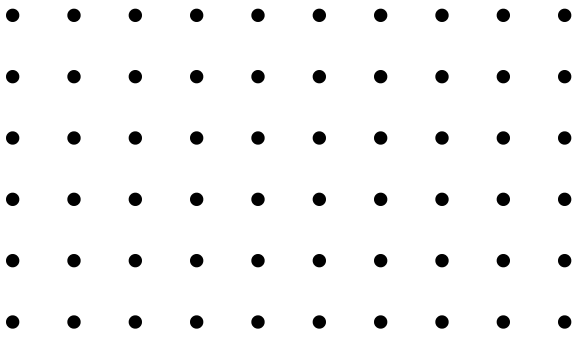

Name: _____

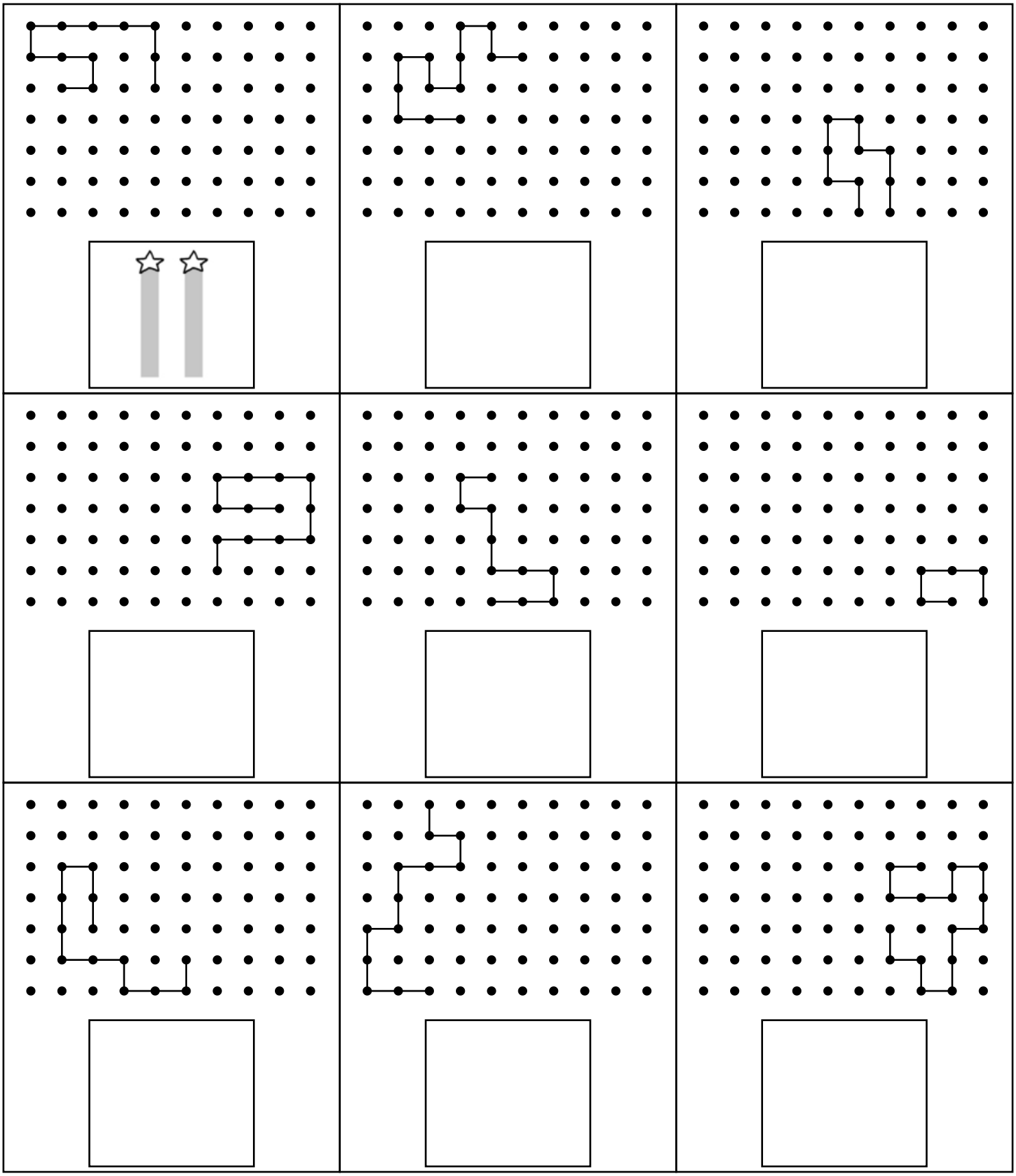

Count the number of lines.

Name: _____

Draw a line from A to B with the given length. You can go horizontal or vertical.
Do not cross lines. You can go to a dot only once.

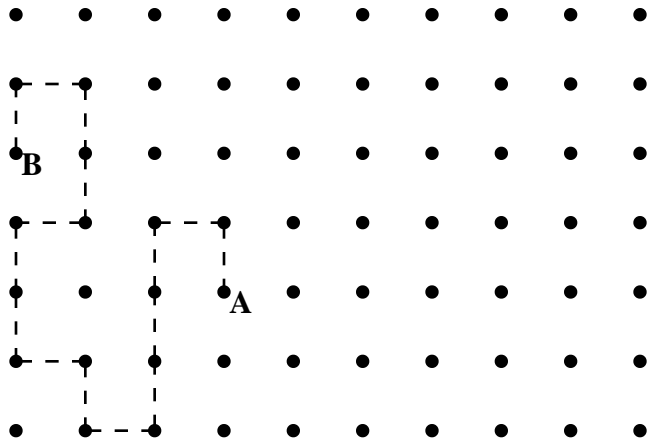

Length = 15

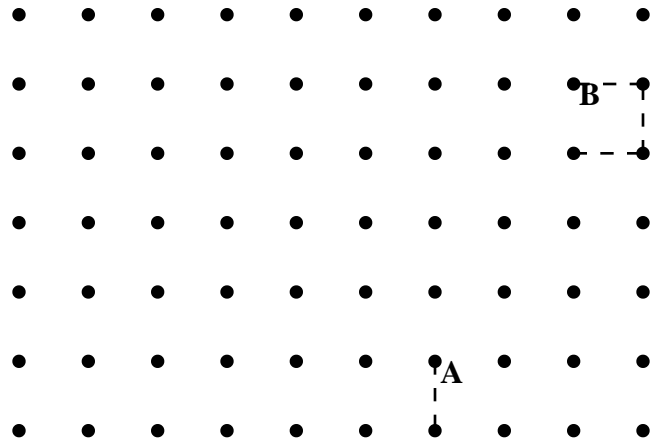

Length = 14

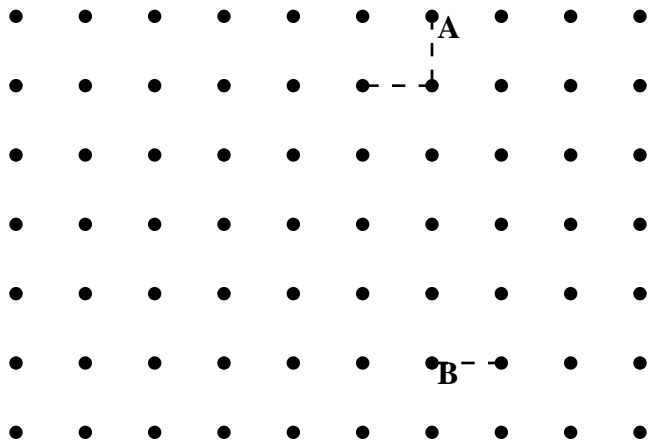

Length = 13

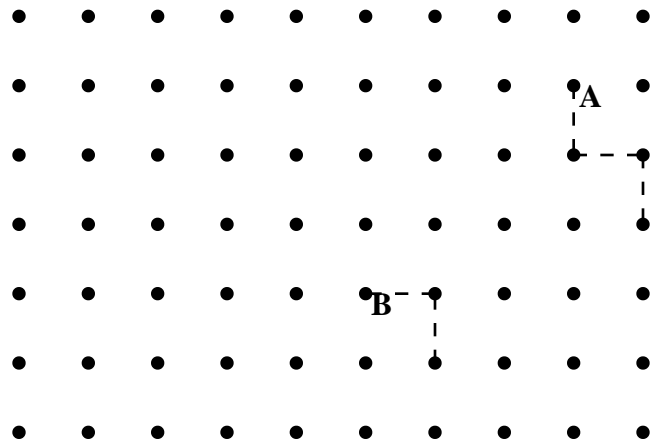

Length = 10

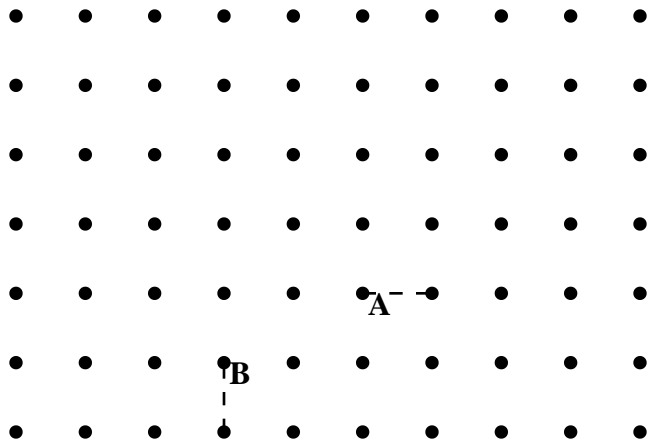

Length = 15

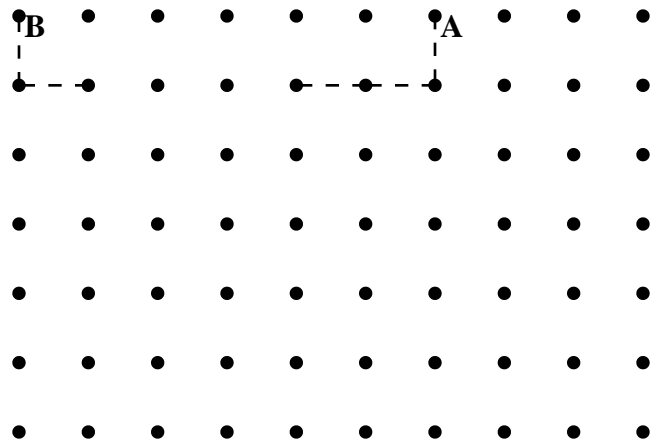

Length = 10

Name: _____

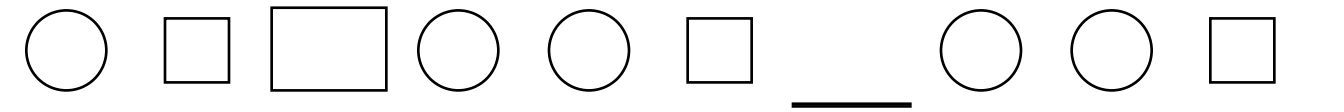

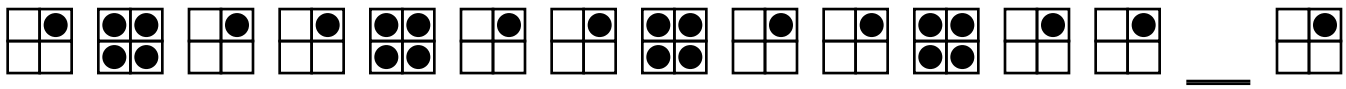

Draw the missing spots in the patterns.
Show the pattern by putting the same letter under each shape or number.

0 7 4 0 7 _ 0 7 4 0 7 4 0

A B C A B C A B C A B C A

3 2 6 3 2 6 3 2 6 3 2 6 _

3 3 5 3 3 5 3 3 5 _ 3 5 3

2 7 7 2 7 7 2 7 7 2 7 _ 2

Name: _____

Draw the missing spots in the patterns.

1 2 7 7 1 2 7 7 1 2 _ 7 1

8 4 7 8 4 7 8 _ 7 8 4 7 8

1 2 0 1 2 0 1 2 0 1 _ 0 1

Draw your own patterns.

6 4 4 4 6 4 4 4 6 4 4 4 6

ABBB pattern

Draw an ABC pattern.

Draw an ABA pattern.

Draw an ABB pattern.

Draw an ABC pattern.

I drew an _____ pattern.

Name: _____

Trace. Then complete the sentence.

I eat pizza.

I eat ice cream.

I eat apples.

I eat _____

t	o	w	t	i	i	o	w	t	i	s	i
p	o	t	a	g	n	w	b	o	f	o	o
s	v	o	p	g	r	h	i	u	o	r	j
f	o	i	t	x	t	o	g	w	o	a	s
l	j	t	g	o	o	i	s	r	t	n	o
n	n	s	m	z	x	n	a	r	t	w	w

Look for these words BACKWARDS in the word search:

got two sit
ran

Cross out the **larger** number.

57	97
65	64
94	86

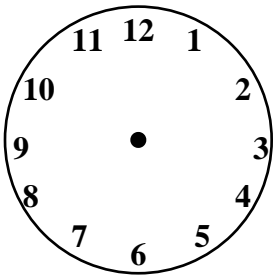

Show 5 o'clock.

3 - 1 = _____

○ 2 ○ 13 ○ 2

5 tens and 9 ones

○ 59 ○ 9 ○ 5

4 is more than

○ 5 ○ 4 ○ 3

word root **re** can mean **again or back** **irrevocable, react, renovate**

Name: _____

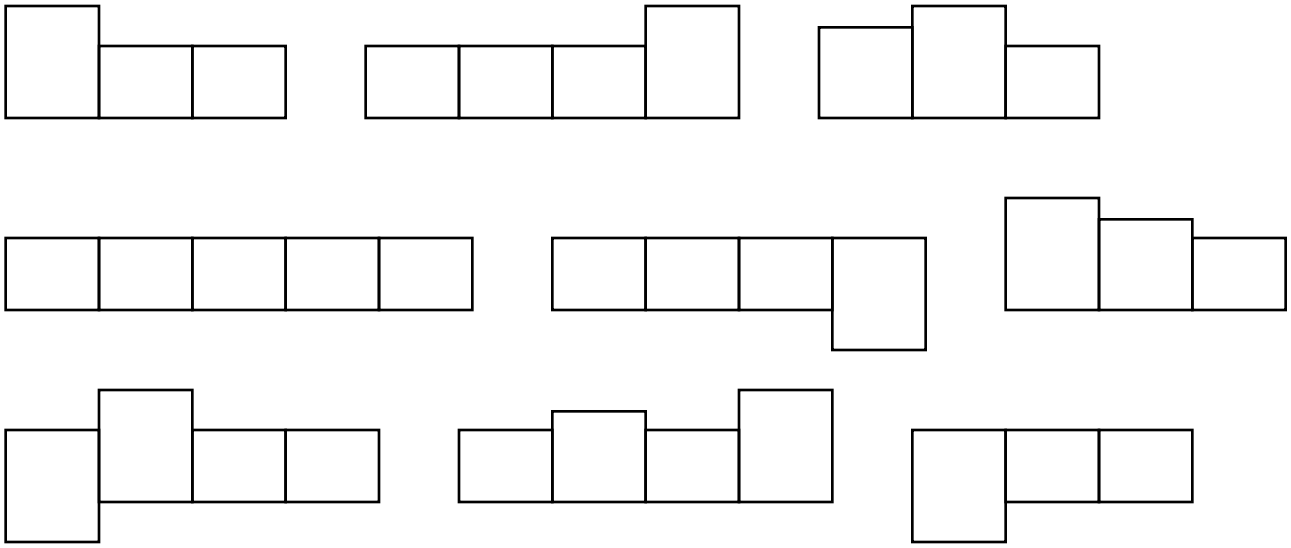

Write the words into the boxes.

week • plan • his • sink • sang • yes • cover • bus • its

across →

2. 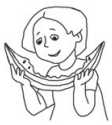 ___t___

4. 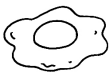 ___gg

down ↓

1. 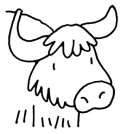 y___k

3. 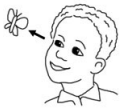 s___ ___

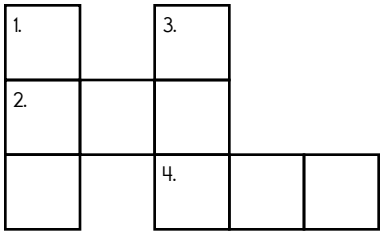

1	2	3	4	5	6	7	8	9	10

7 + 1 = _____

7 + 1 = _____

Draw ○

1	2	3	4	5	6	7	8	9	10

6 + 3 = _____

6 + 3 = _____

Draw □ and ○

1	2	3	4	5	6	7	8	9	10

9 + 1 = _____

9 + 1 = _____

word root **loqu** can mean **talk** **eloquent, loquacious**

Name: _____

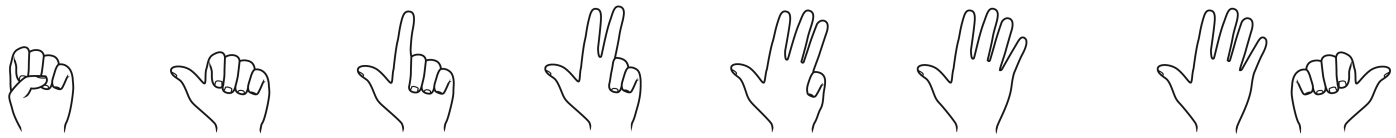

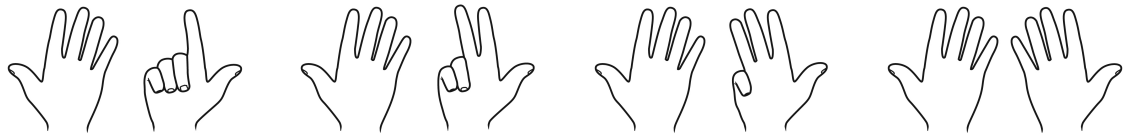

Start from 2. Count by 1.

2 _____ _____ _____ _____ _____ _____ _____

2 2 + 1 2 + 2 2 + 3 2 + 4 2 + 5 2 + 6

_____ _____ _____ _____

2 + 7 2 + 8 2 + 9 2 + 10

2 (+ 3) 5 2 ( ) 9 2 ( ) 4

2 (+ 10) 12 2 ( ) 8 2 ( ) 3

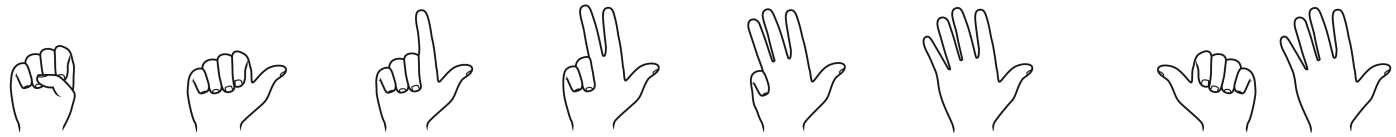

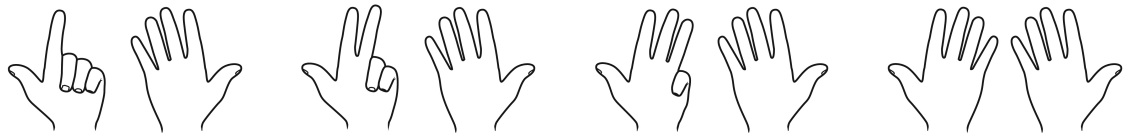

Start from 2. Count by 1.

2 _____ _____ _____ _____ _____ _____ _____

2 2 + 1 2 + 2 2 + 3 2 + 4 2 + 5 2 + 6

_____ _____ _____ _____

2 + 7 2 + 8 2 + 9 2 + 10

2 (+ 3) 5 2 ( ) 11 2 ( ) 8

Name: _____

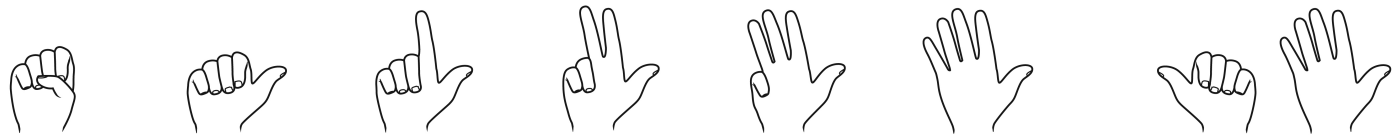

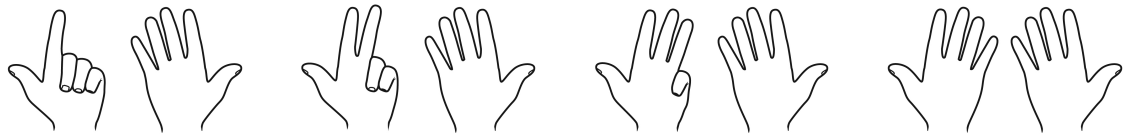

Start from 2. Count by 1.

2 _____ _____ _____ _____ _____ _____

2 + 1 2 + 2 2 + 3 2 + 4 2 + 5 2 + 6

_____ _____ _____ _____

2 + 7 2 + 8 2 + 9 2 + 10

2 + 3 = _____ 2 + 6 = _____ 2 + 4 = _____

2 + 1 = _____ 2 + 10 = _____ 2 + 2 = _____

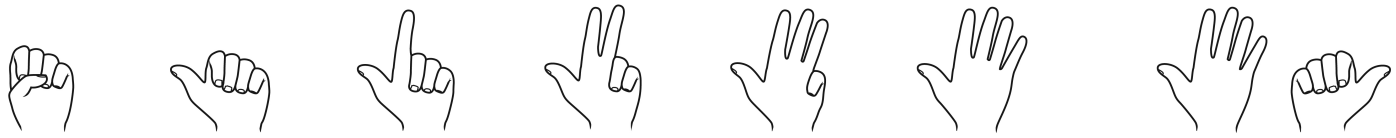

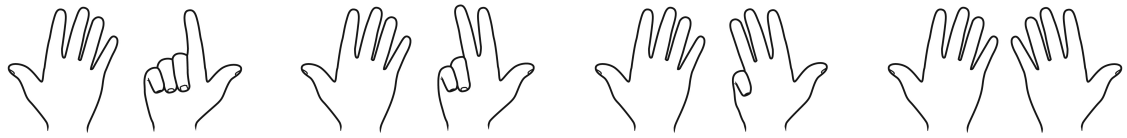

Start from 2. Count by 1.

2 _____ _____ _____ _____ _____ _____

2 + 1 2 + 2 2 + 3 2 + 4 2 + 5 2 + 6

_____ _____ _____ _____

2 + 7 2 + 8 2 + 9 2 + 10

2 + 8 = _____ 2 + 9 = _____ 2 + 6 = _____

Name: _____

Complete the pattern.

3 6 9 12 15 18 21 ____

4 8 12 16 20 24 28 ____

5 10 15 20 25 30 35 ____

1 2 3 4 5 6 7 ____

2 4 6 8 10 12 14 ____

Choose three colors. Color words that belong in the same category with the same color.

toothbrush ant shampoo ladybug

towels bee soap wasp

Little Boy Blue Jack fly paper

word root **tract** can mean **draw out or draw** **contract, contraction, extract**

Subscribe to Get Answer Keys

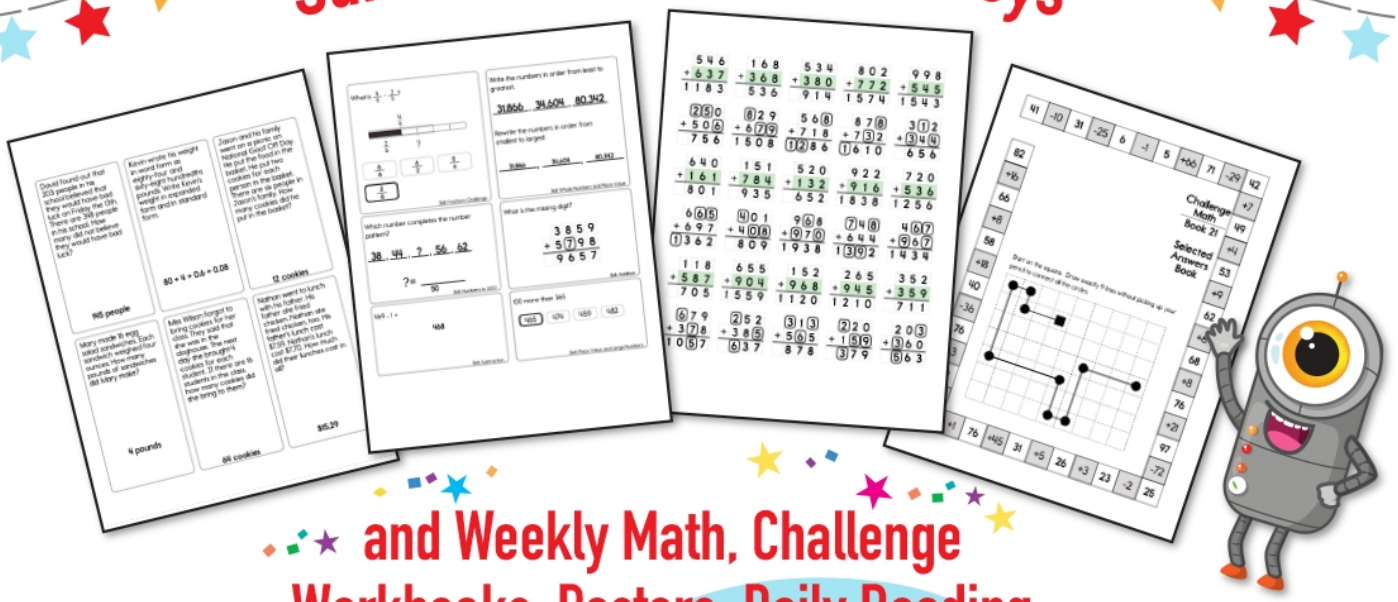

and Weekly Math, Challenge Workbooks, Posters, Daily Reading, and so much more!

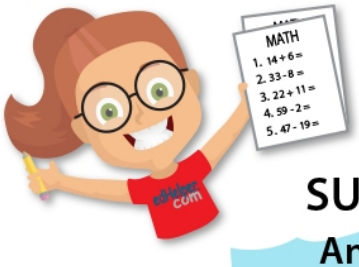

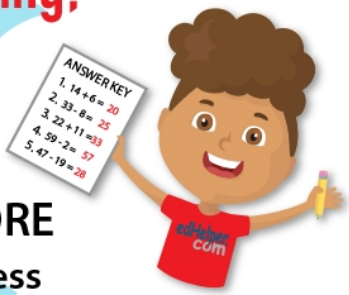

SUBSCRIBE TO RECEIVE EVEN MORE

Answer Keys • Effective Activities • Access to as many printables as you need!

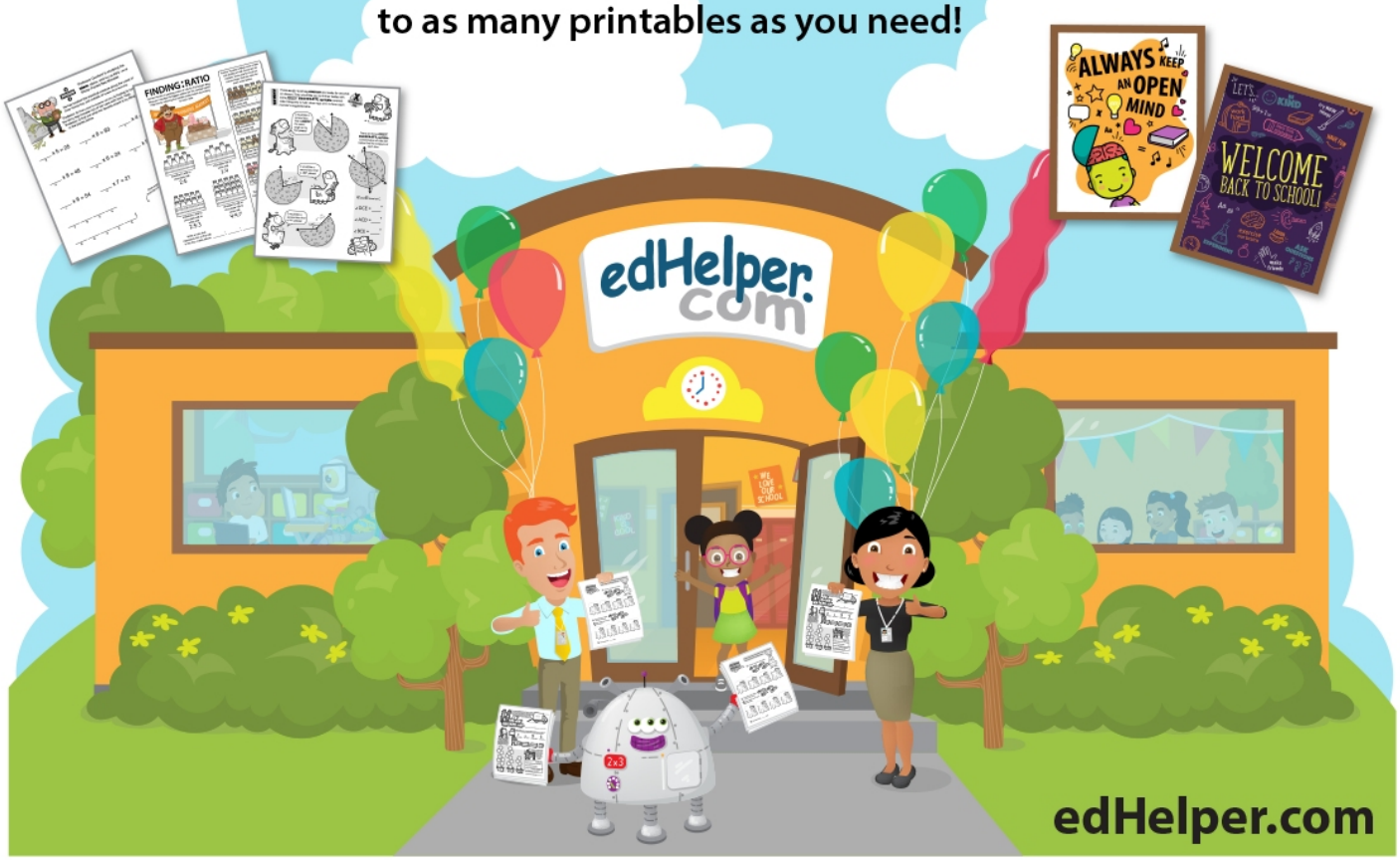

edHelper.com

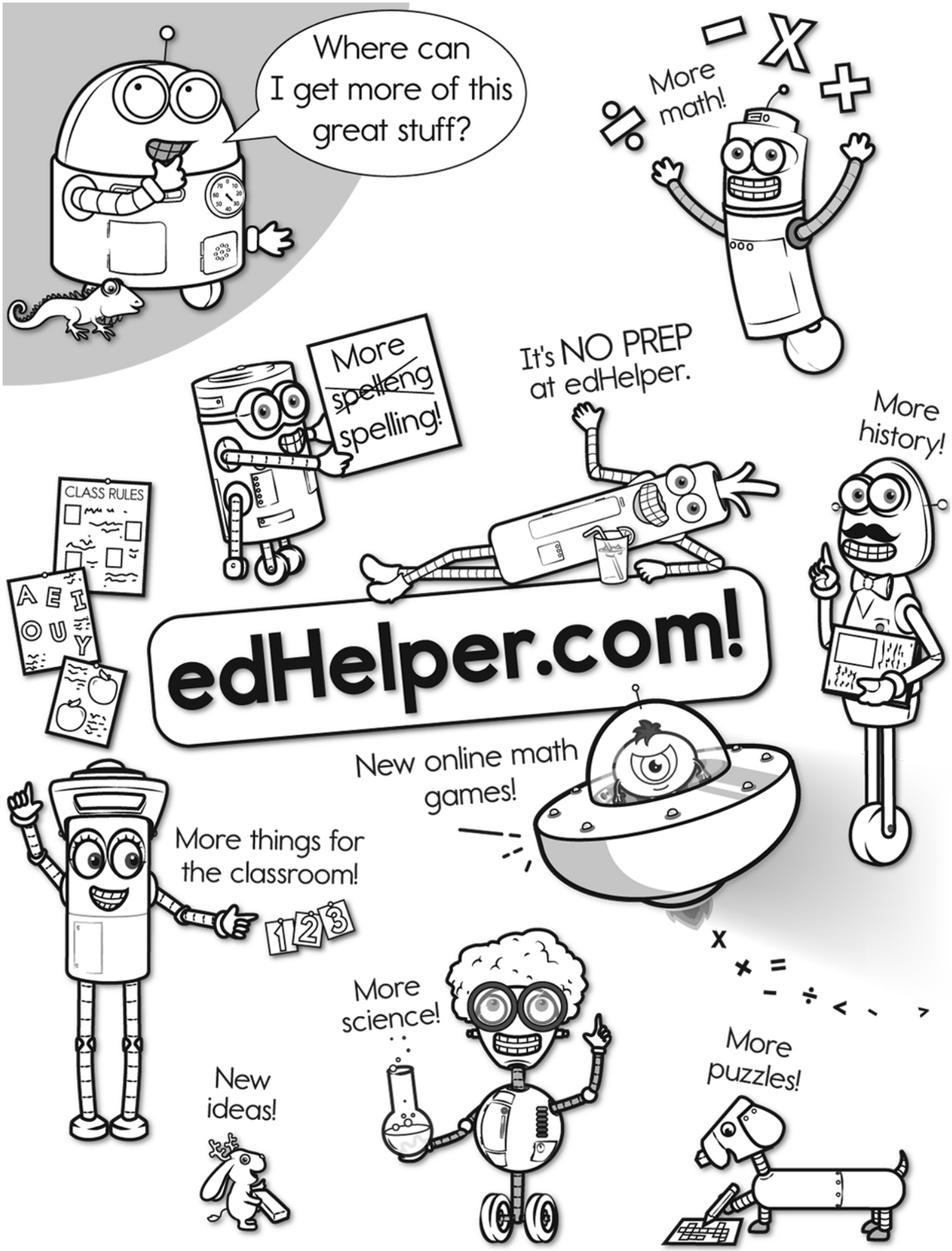
Where can I get more of this great stuff?
More math!
More spelleng spelling!
It's NO PREP at edHelper.
More history!
CLASS RULES
A E I O U Y
edHelper.com!
New online math games!
More things for the classroom!
1 2 3
More science!
More puzzles!
New ideas!

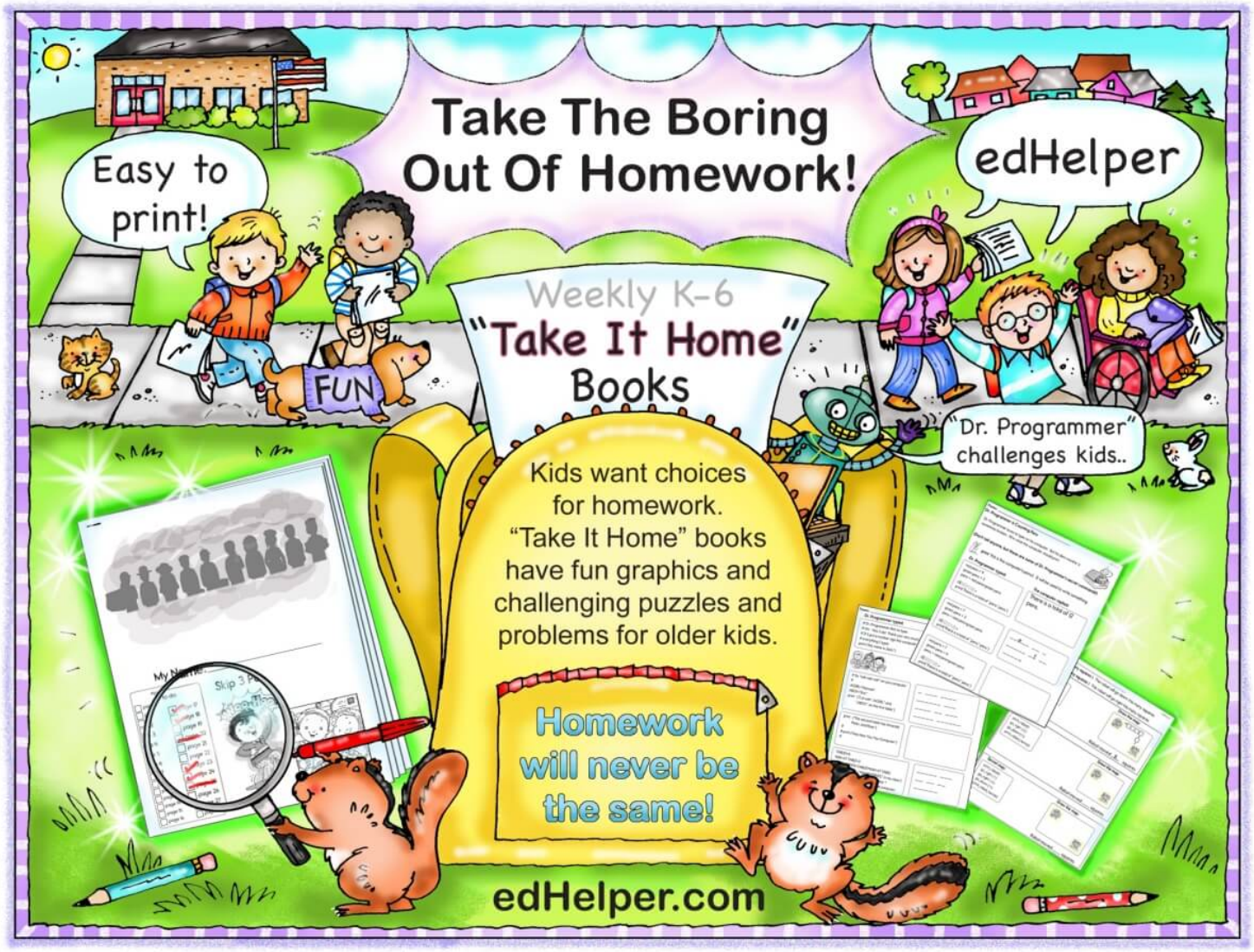
Take The Boring Out Of Homework!
Easy to print!
edHelper
Weekly K-6
"Take It Home" Books
FUN
"Dr. Programmer" challenges kids..
Kids want choices for homework. "Take It Home" books have fun graphics and challenging puzzles and problems for older kids.
Homework will never be the same!
edHelper.com